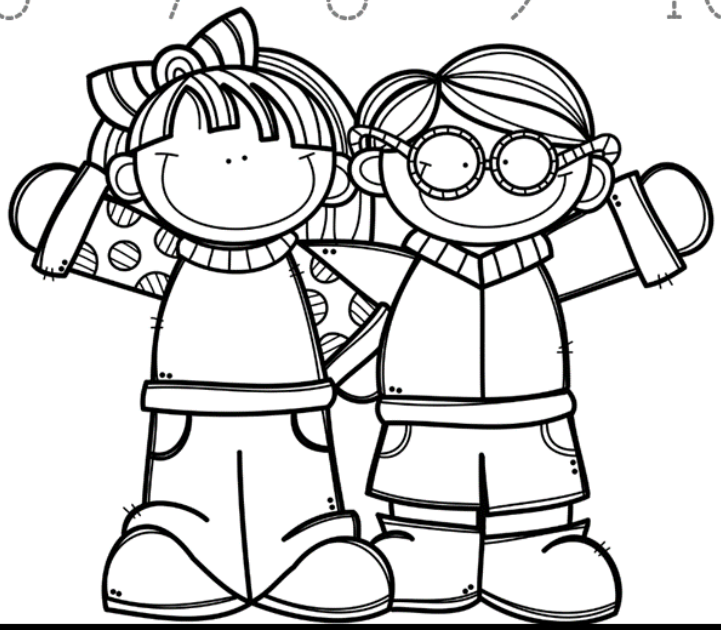

Remarca y repasa los números del 1 al 10

1 -- 2 -- 3 -- 4 -- 5 --

6 -- 7 -- 8 -- 9 - 10

1 -- 2 -- 3 -- 4 -- 5 --

6 -- 7 -- 8 -- 9 - 10

1 -- 2 -- 3 -- 4 -- 5 --

6 -- 7 -- 8 -- 9 - 10

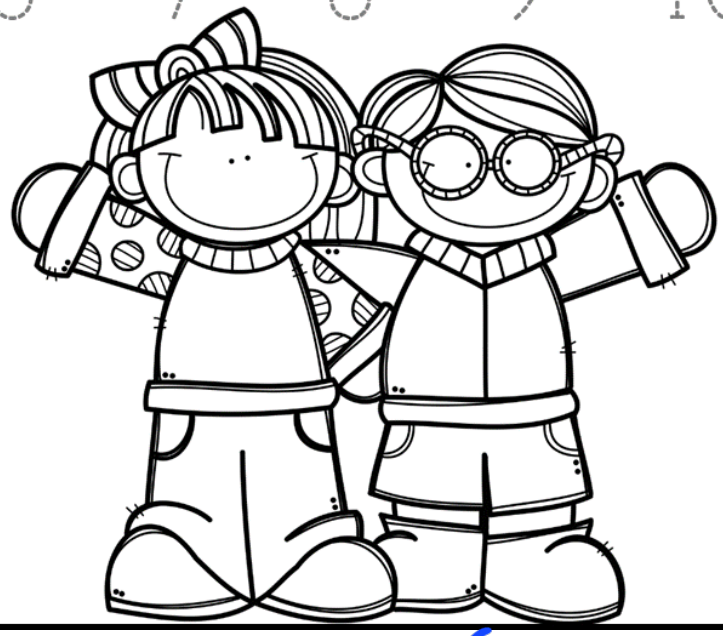

Remarca y repasa los números del 1 al 10

1 -- 2 -- 3 -- 4 -- 5 --

6 -- 7 -- 8 -- 9 - 10

1 -- 2 -- 3 -- 4 -- 5 --

6 -- 7 -- 8 -- 9 - 10

1 -- 2 -- 3 -- 4 -- 5 --

6 -- 7 -- 8 -- 9 - 10

¿Cuántos hay?

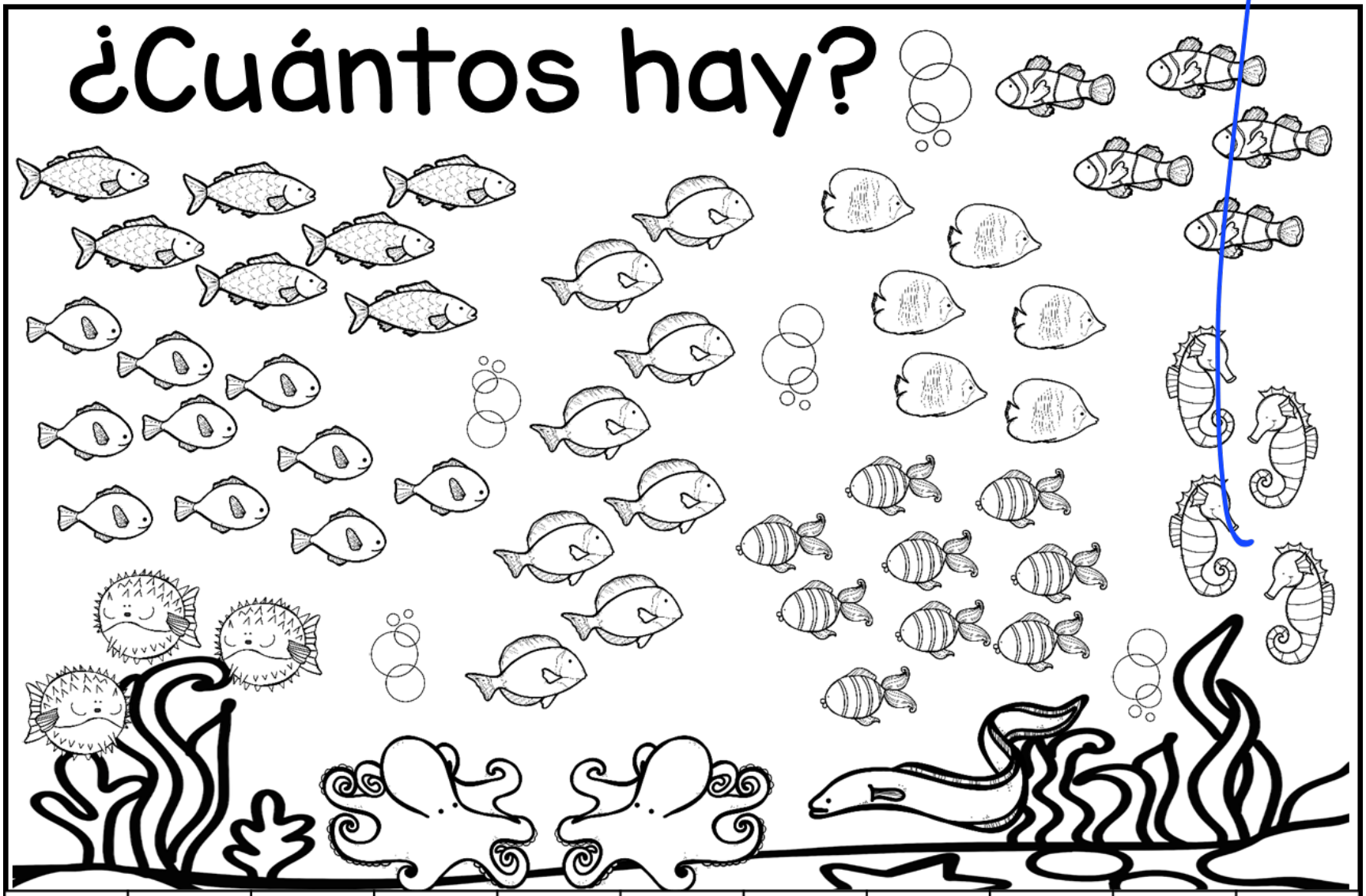

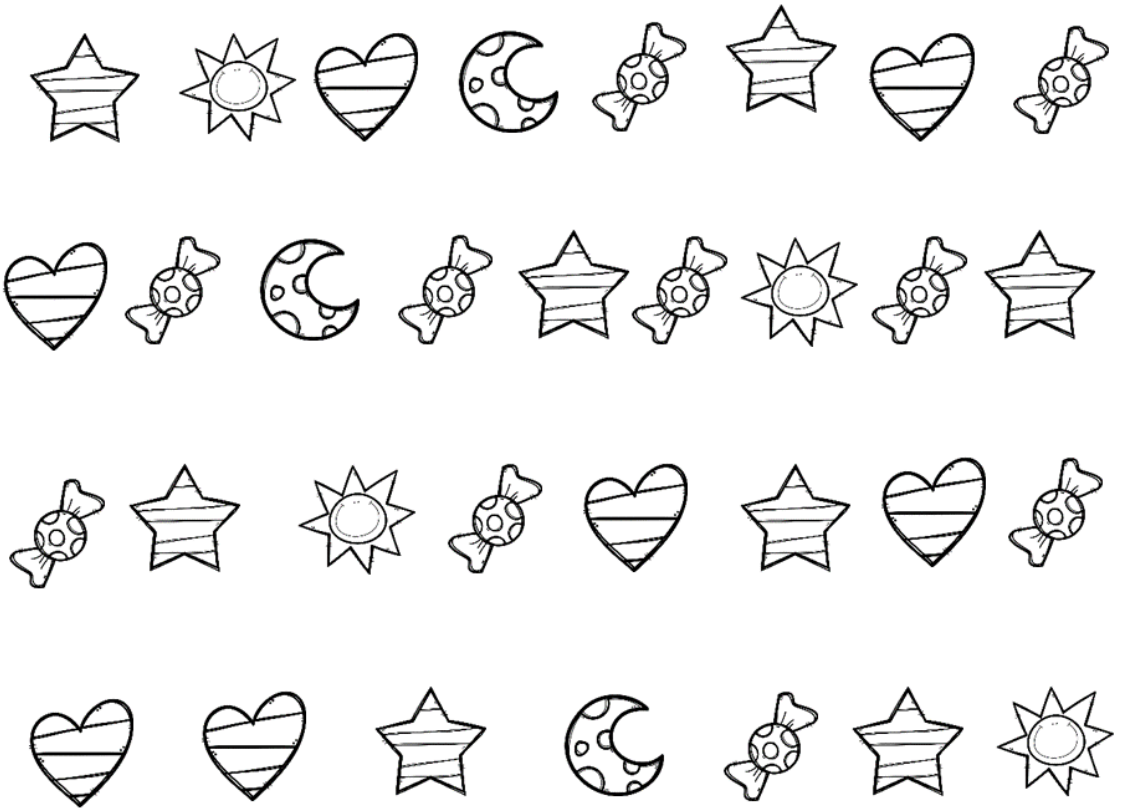

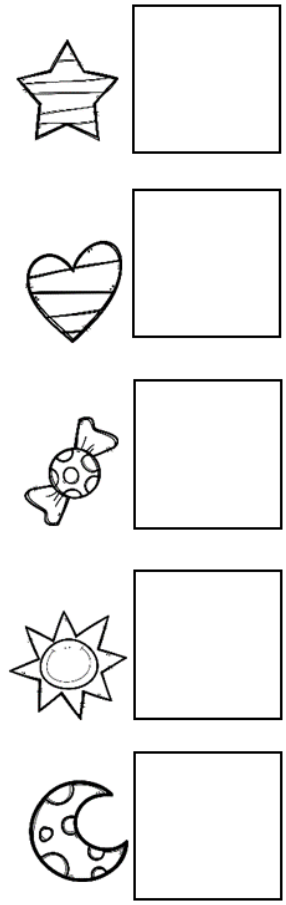

Cuenta cuántos hay de cada dibujo y escríbelo dentro del cuadrado.
Al final coloréalos.

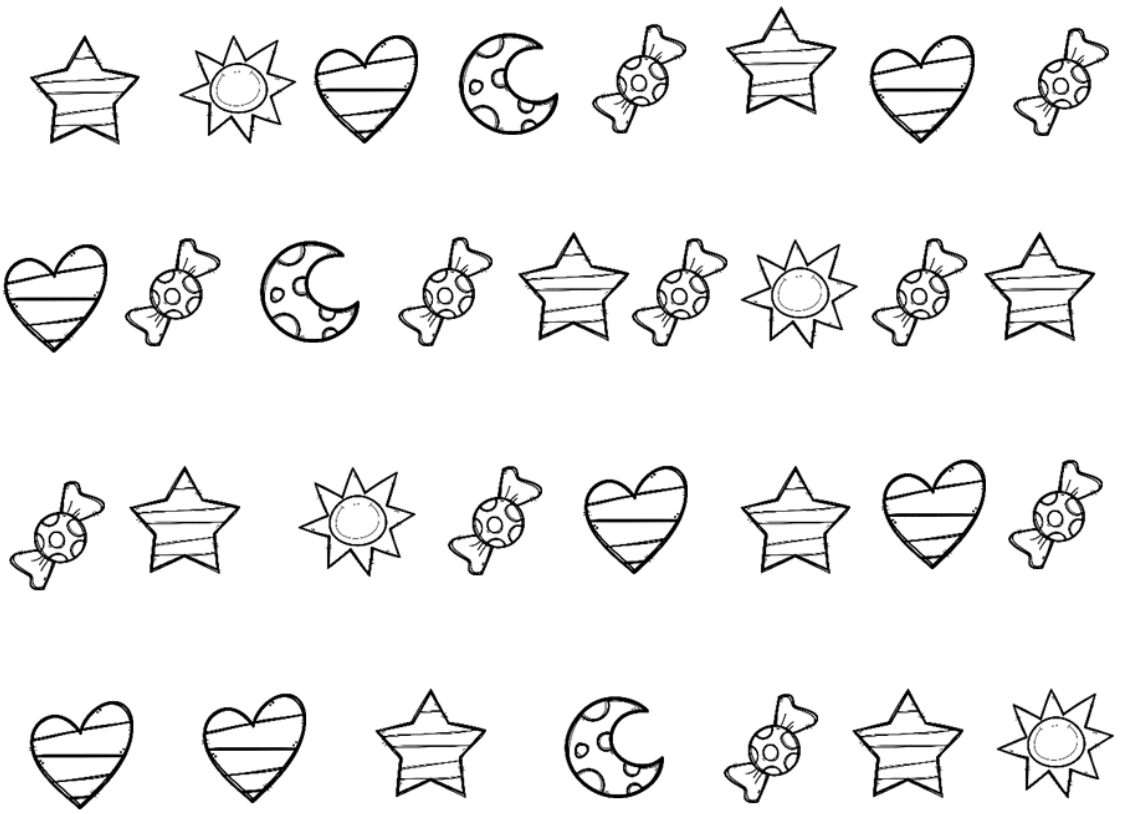

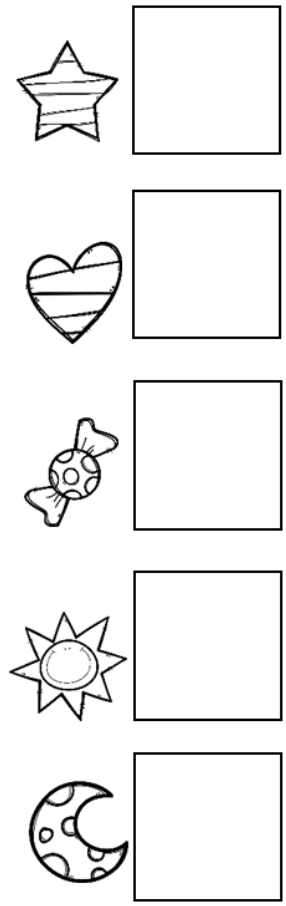

Cuenta cuántos hay de cada dibujo y escríbelo dentro del cuadrado.
Al final coloréalos.

Vamos a contar

Cuenta cuántos hay de cada dibujo y escríbelo dentro del cuadrado. Al final colorea la imagen.

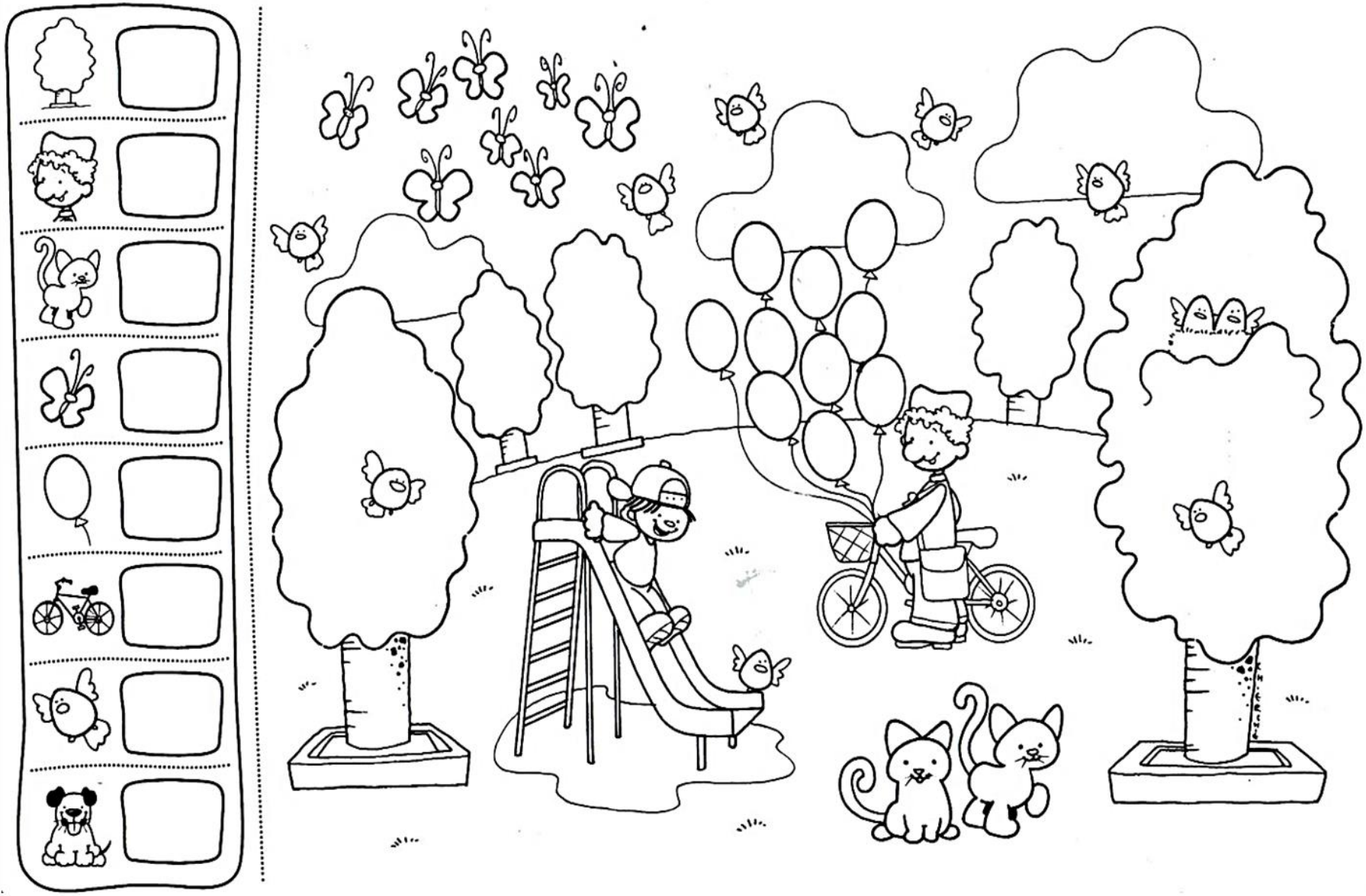

Une los puntos del 1 al 10 para descubrir las imágenes

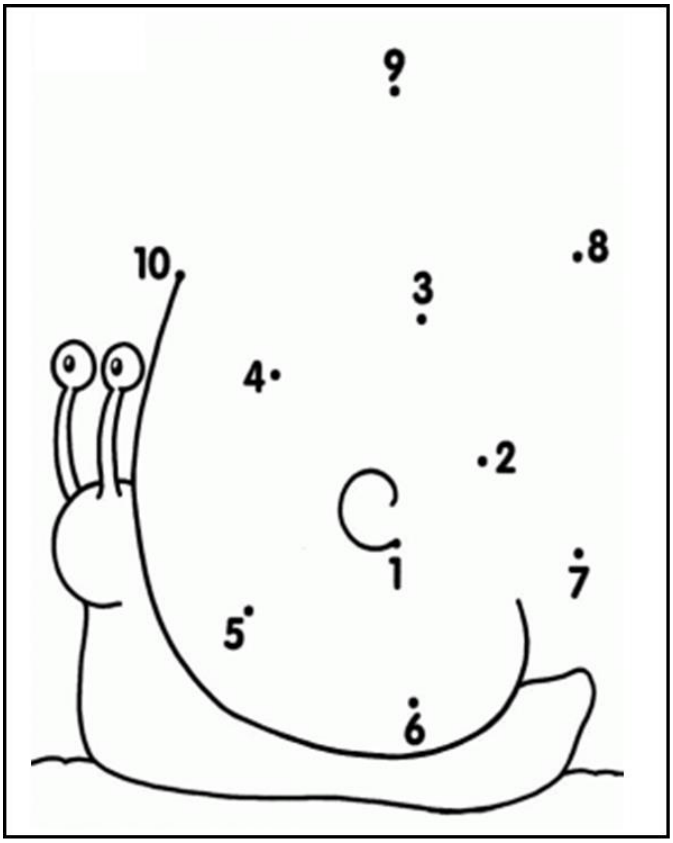

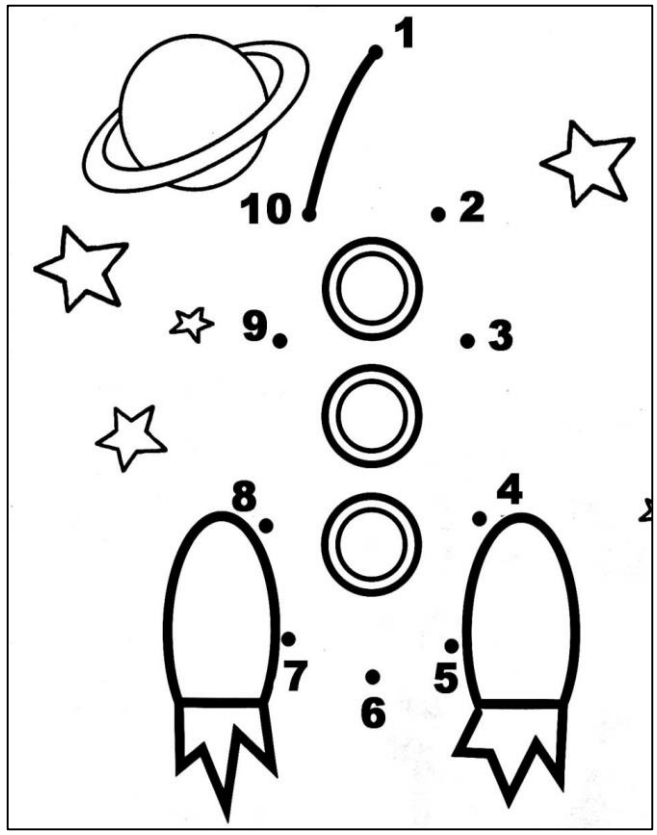

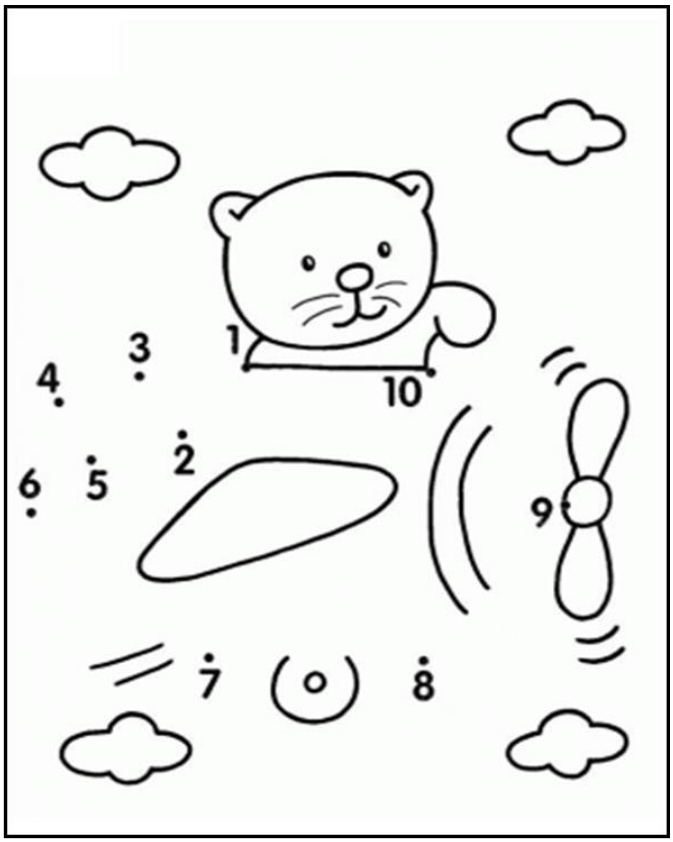

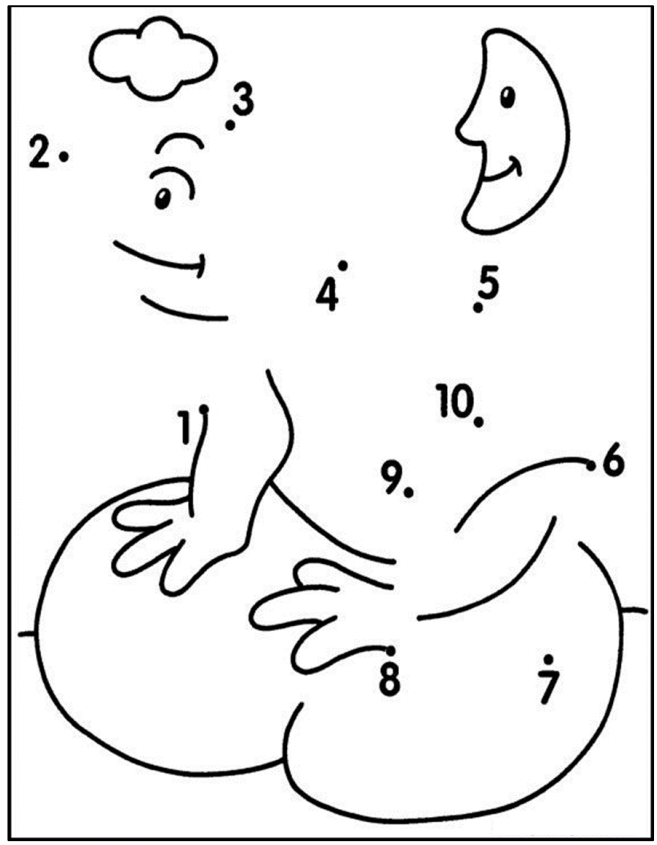

Recorta las tarjetas y ordénalas del 1 al 10. pégalas en tu cuaderno.

10	5	2	8	3
○○○○○ ○○○○○	○○○○○	○○	○○○○○ ○○○	○○○
7	1	9	4	6
○○○○○ ○○	○	○○○○○ ○○○○	○○○○	○○○○○ ○

Recorta las tarjetas y ordénalas del 1 al 10. pégalas en tu cuaderno.

10	5	2	8	3
○○○○○ ○○○○○	○○○○○	○○	○○○○○ ○○○	○○○
7	1	9	4	6
○○○○○ ○○	○	○○○○○ ○○○○	○○○○	○○○○○ ○

Recorta y une cada número con la cantidad que le corresponde

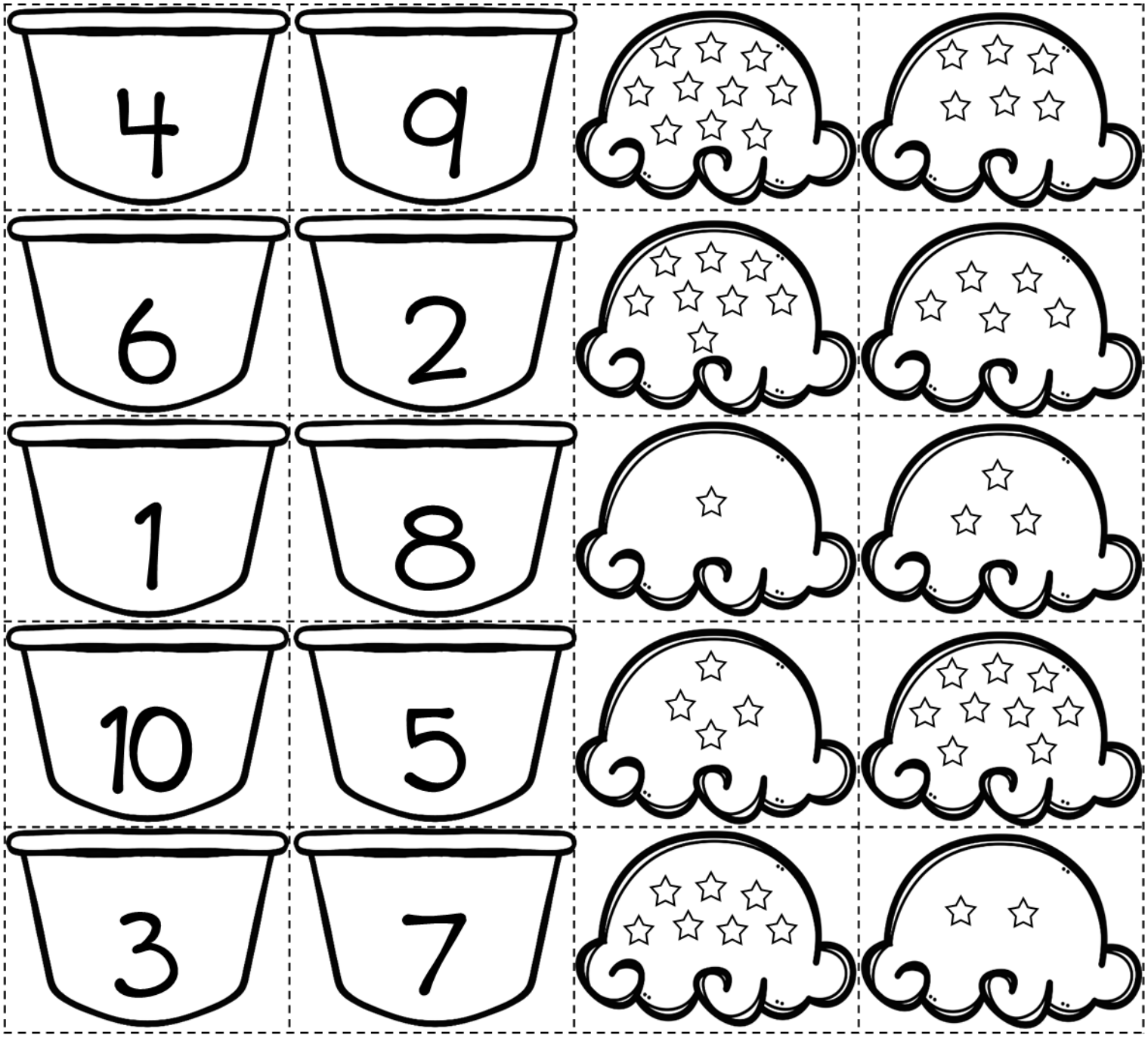

Cuenta y escribe el número en el espacio vacío. Al final colorea todos los animales.

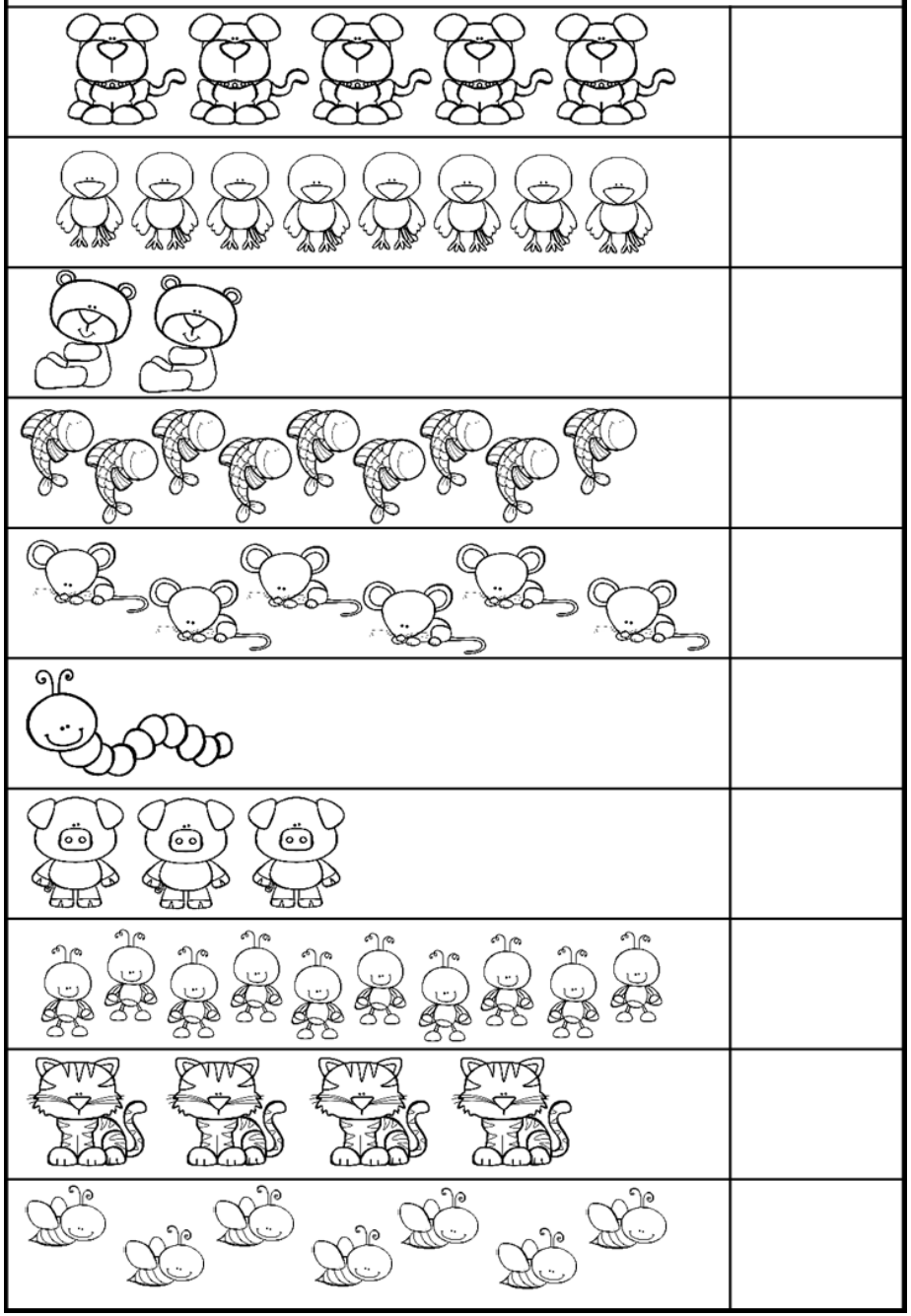

Cuenta y escribe el número en el espacio vacío. Al final colorea todos los animales.

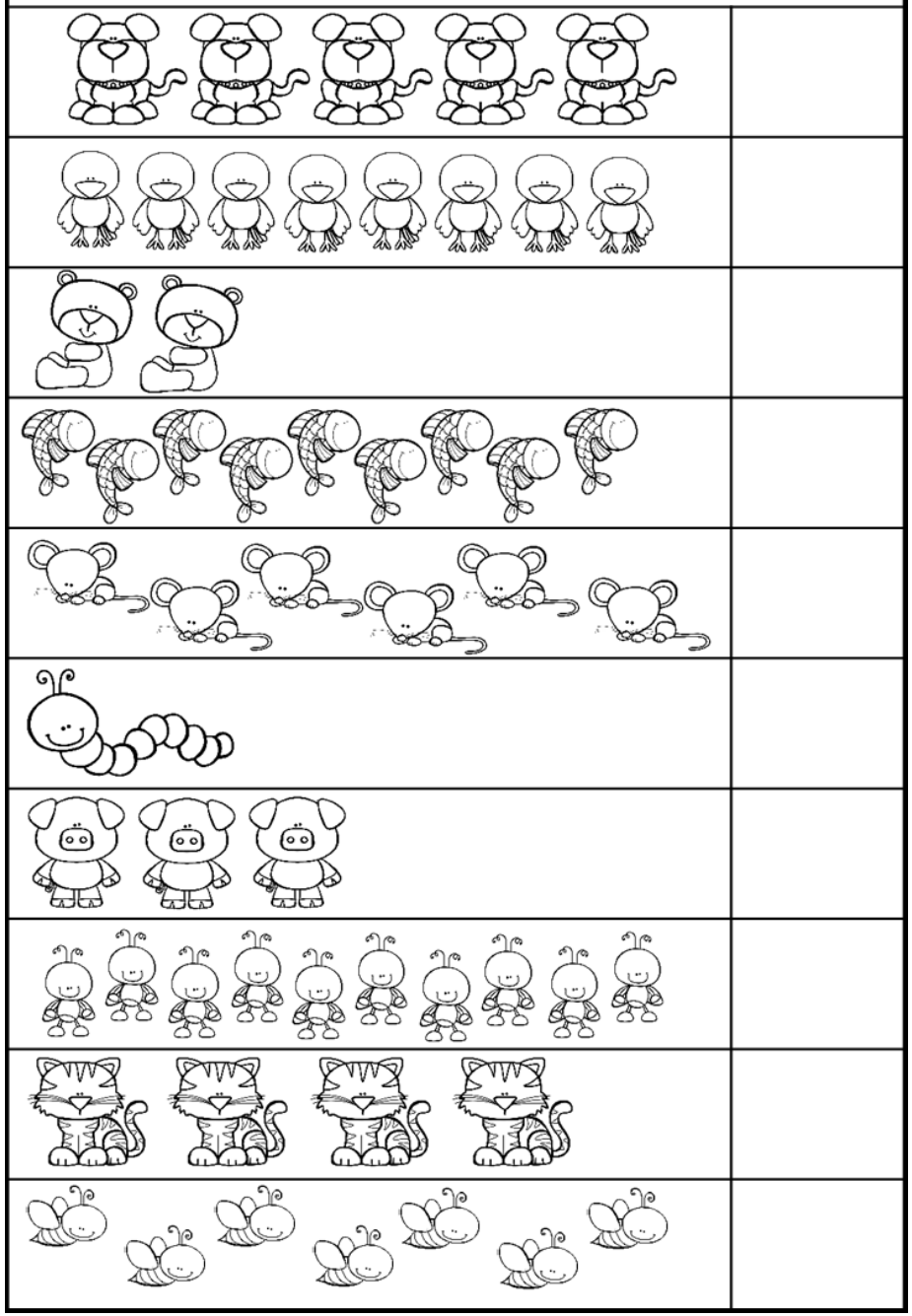

¿Dónde hay más?

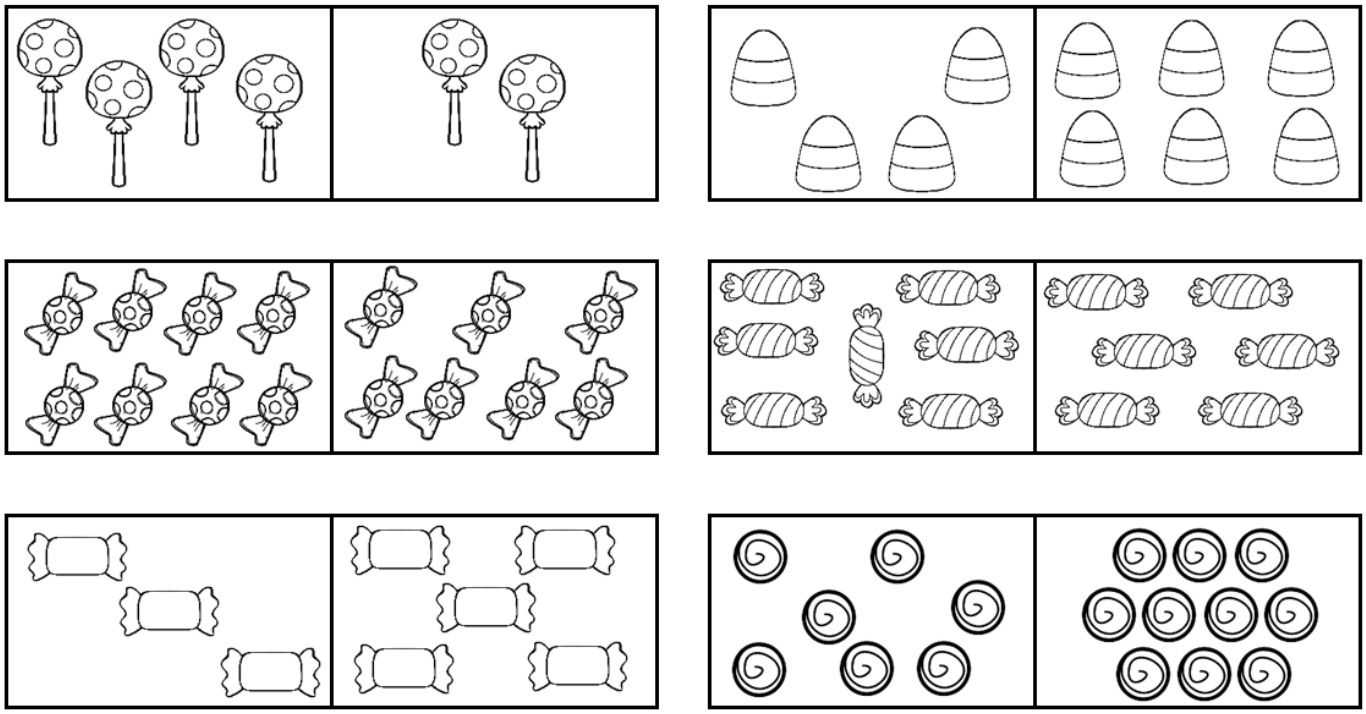

Tacha el lado que tenga más en cada comparación.

¿Dónde hay más?

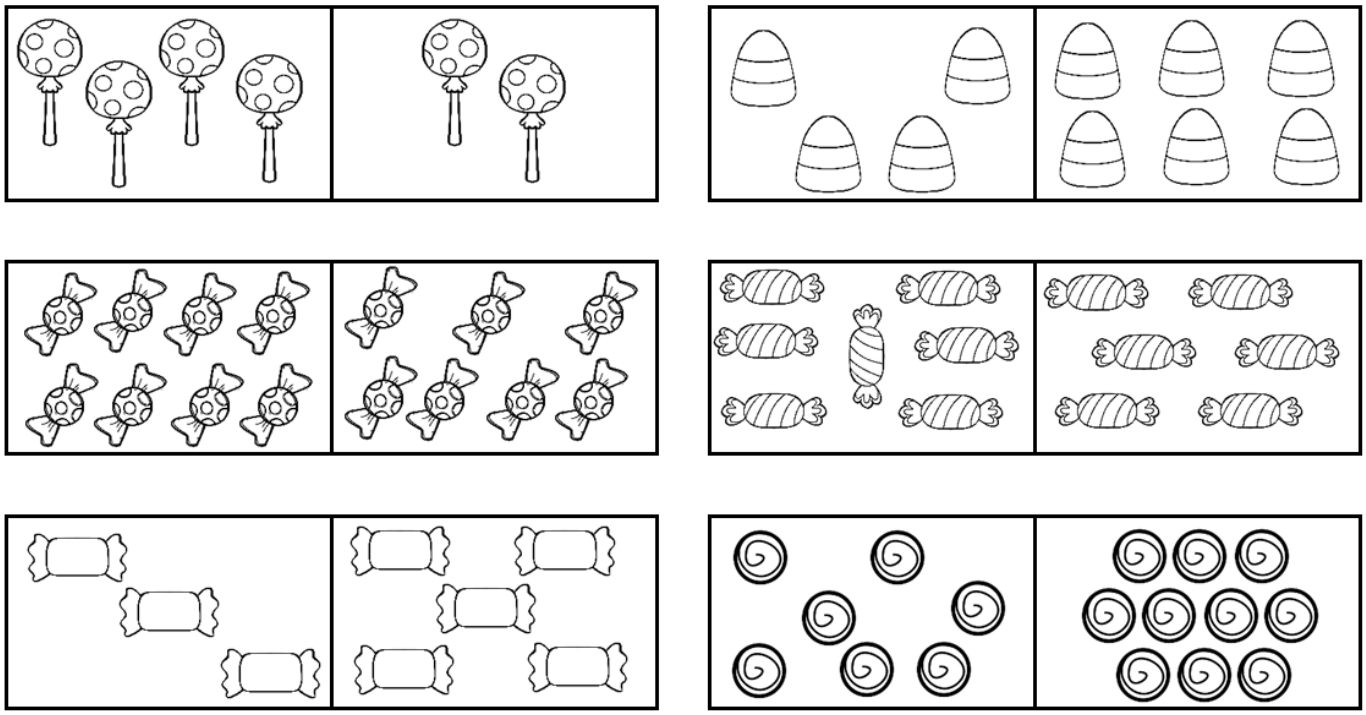

Tacha el lado que tenga más en cada comparación.

Recorta y une cada número con la cantidad que le corresponde

1	6		
2	7		
3	8		
4	9		
5	10		

Recorta y une cada número con la cantidad que le corresponde

1	6		
2	7		
3	8		
4	9		
5	10		

Tacha los que sobran para tener 10

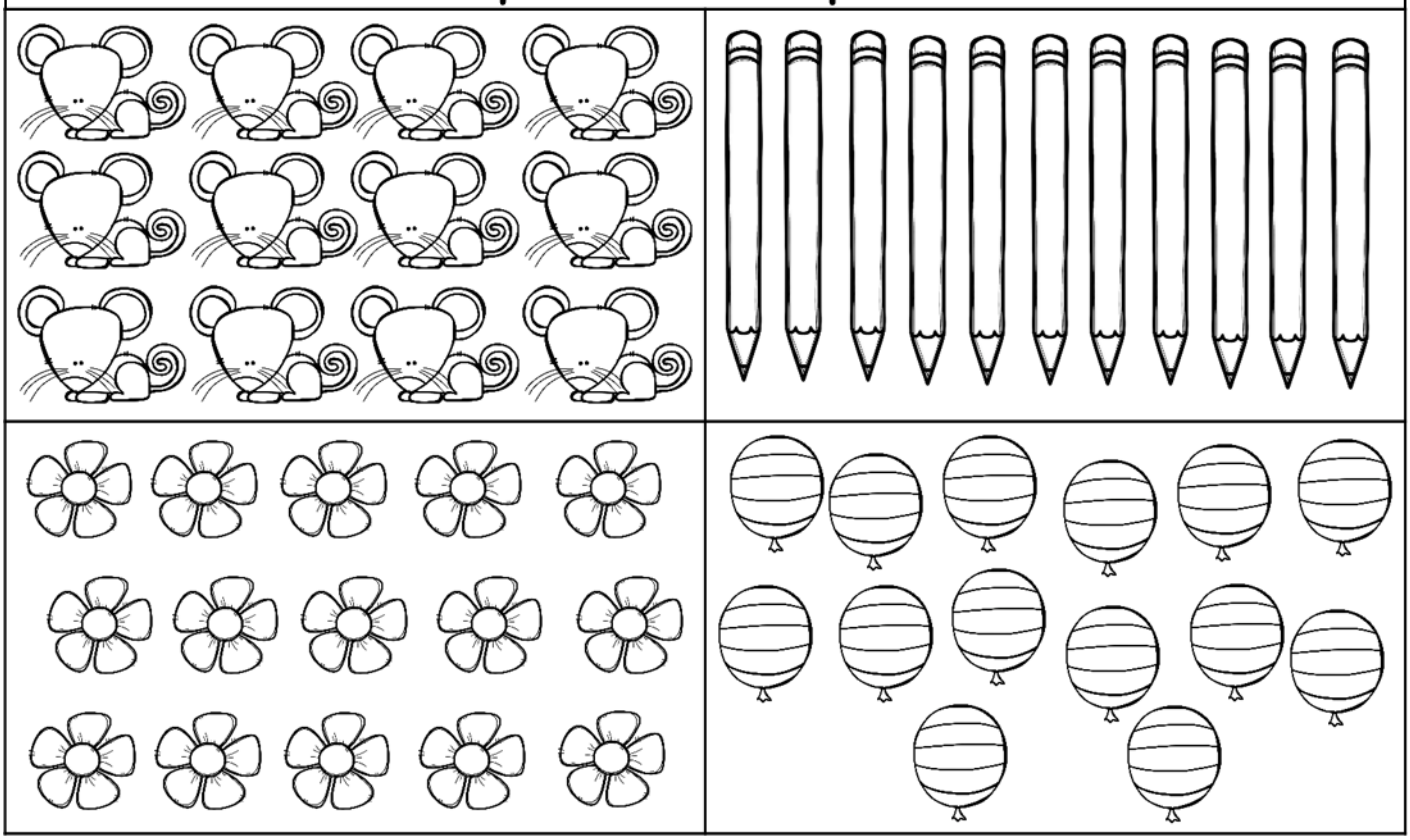

Tacha los que sobran para tener 10

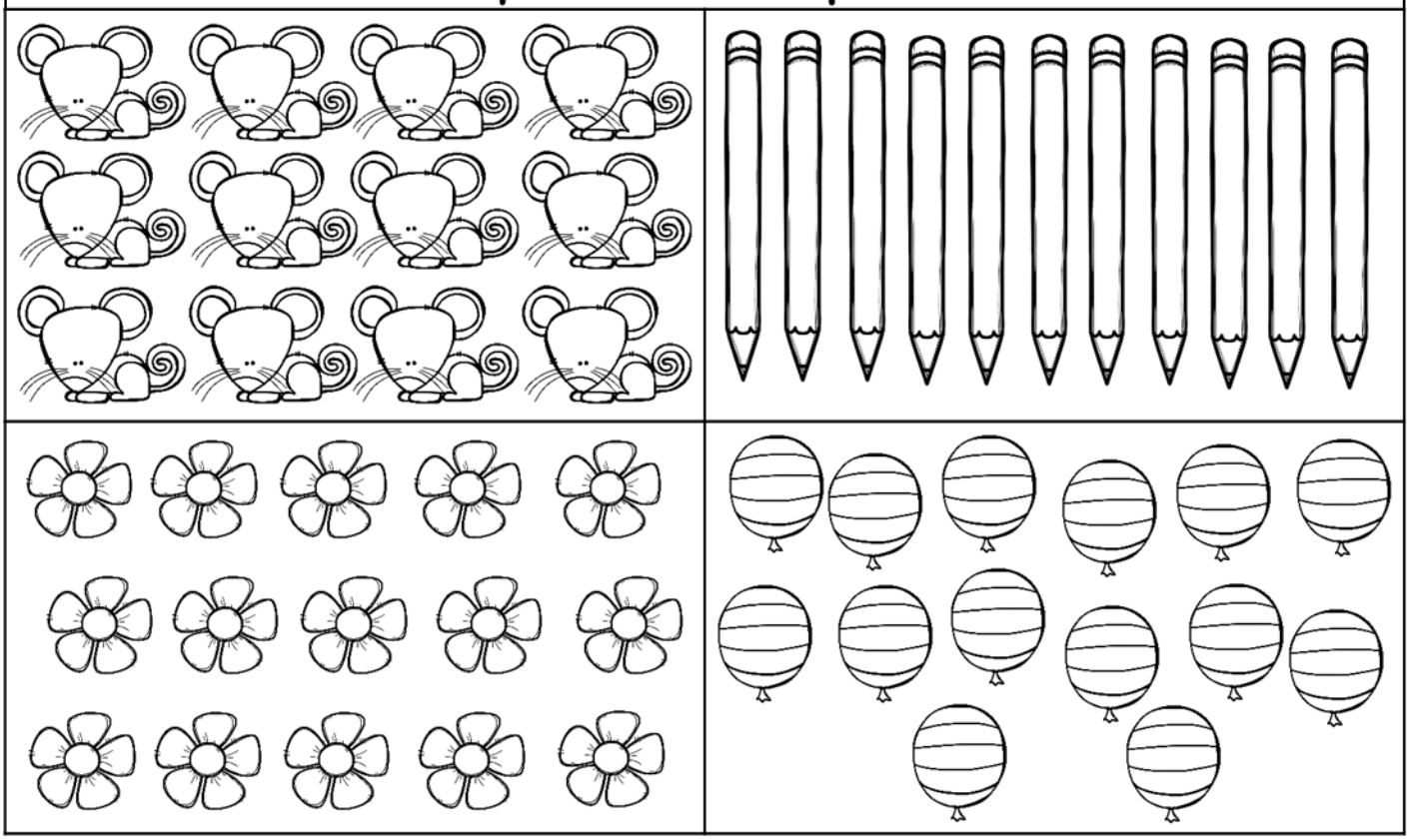

La máquina de juntar

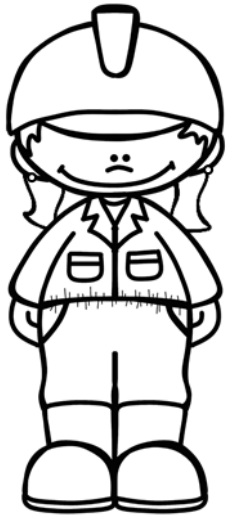

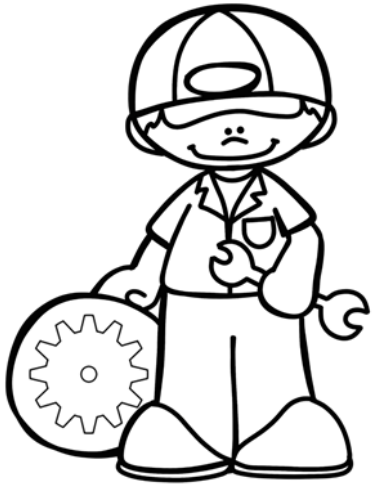

Utiliza tu máquina, mete en cada tubo la cantidad indicada, luego escribe cuánto hay dentro.

Tubo rojo	Tubo verde	Total
3	4	
2	2	
5	5	
1	7	
8	2	
4	4	
9	1	
6	3	

La máquina de juntar

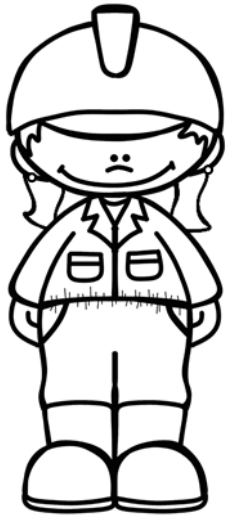

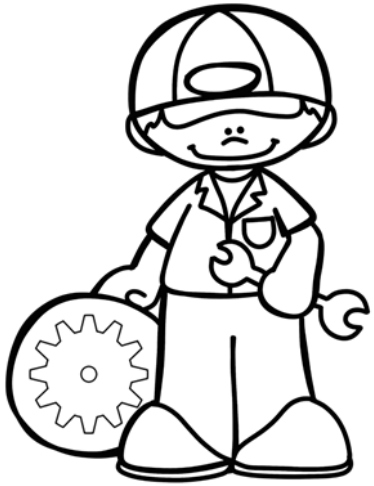

Utiliza tu máquina, mete en cada tubo la cantidad indicada, luego escribe cuánto hay dentro.

Tubo rojo	Tubo verde	Total
3	4	
2	2	
5	5	
1	7	
8	2	
4	4	
9	1	
6	3	

La gallina y sus 15 pollitos

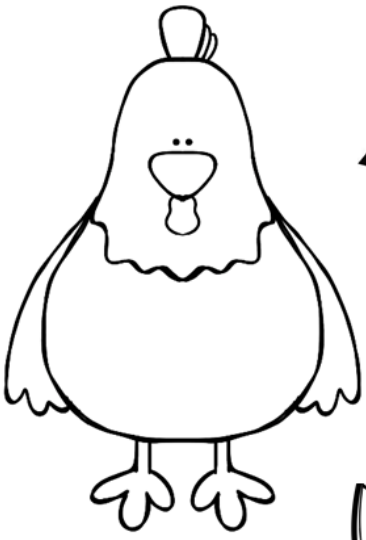

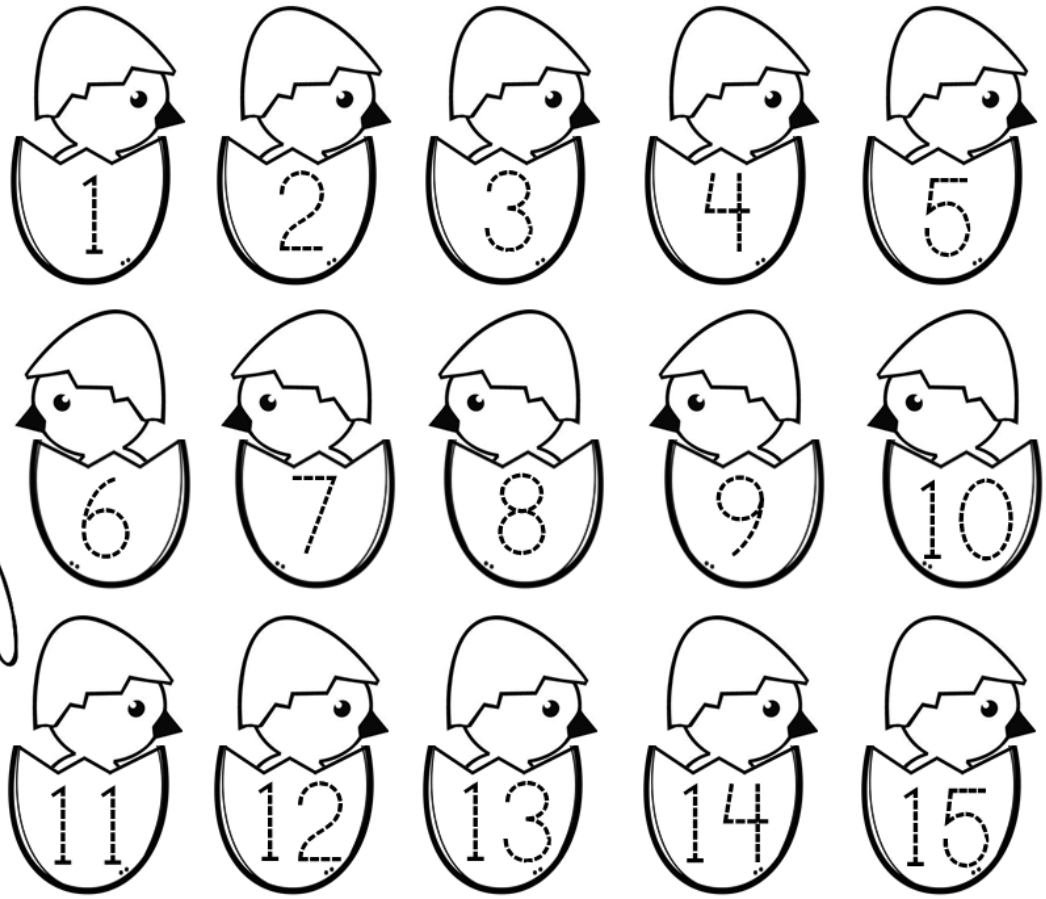

La gallina y sus 15 pollitos

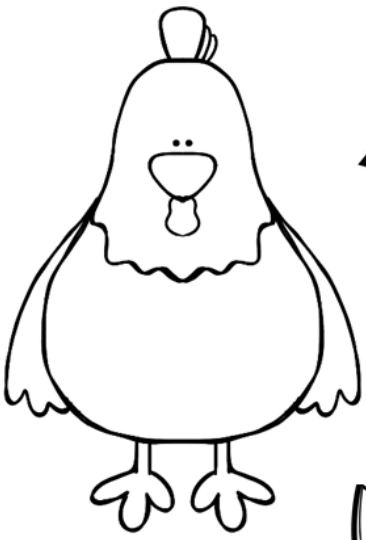

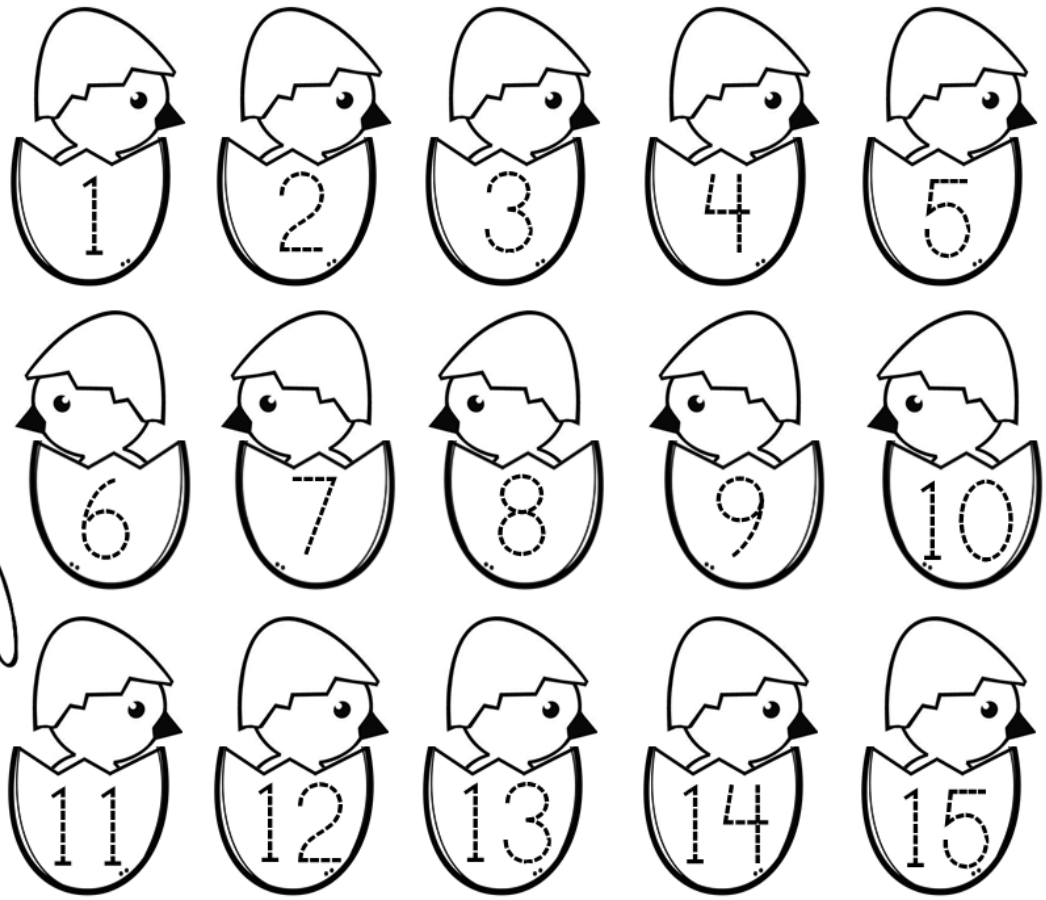

Cuenta los juguetes y escribe cuántos son

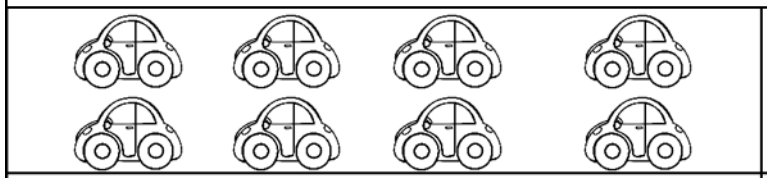

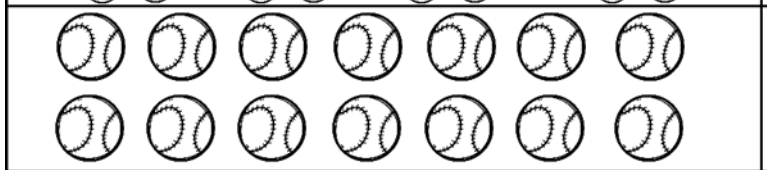

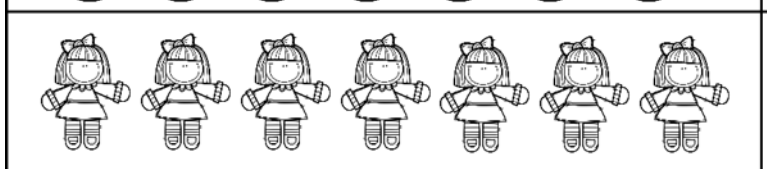

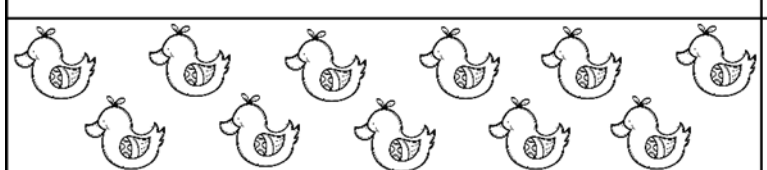

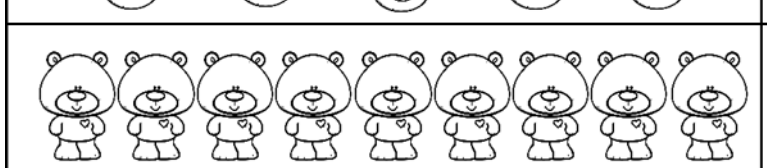

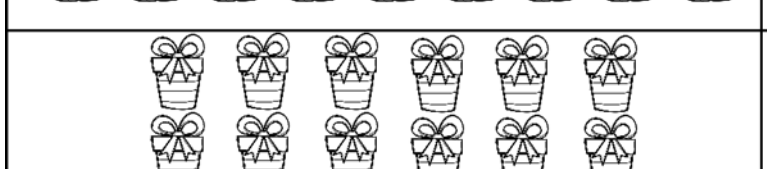

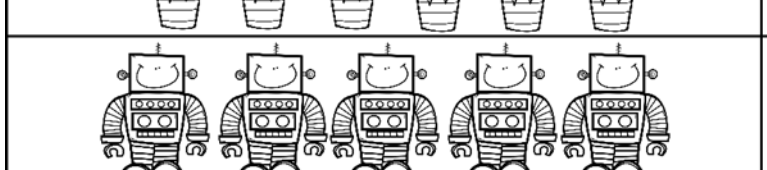

Cuenta los juguetes y escribe cuántos son

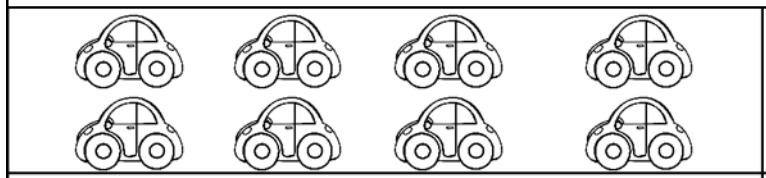

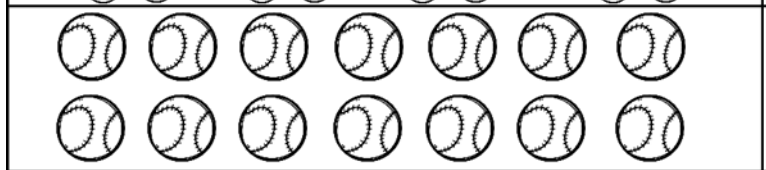

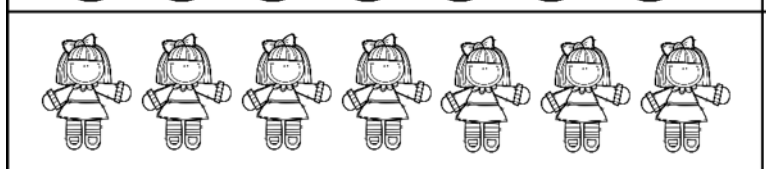

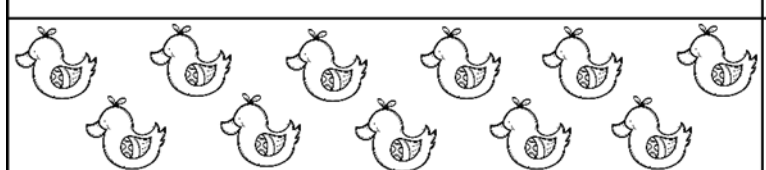

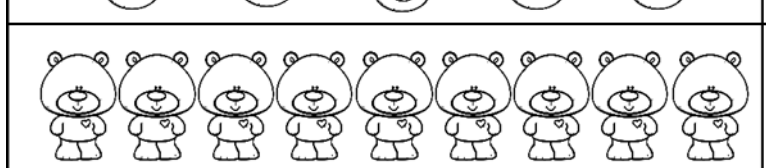

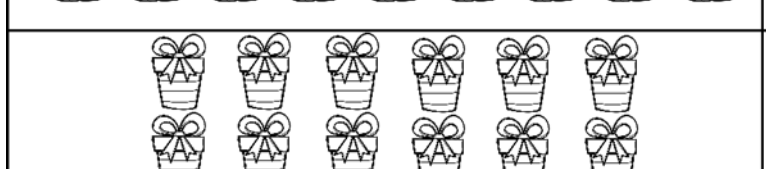

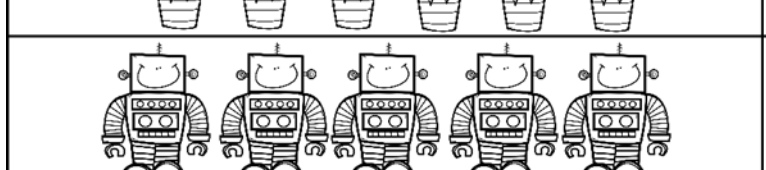

Dibuja lo que falta para tener 15

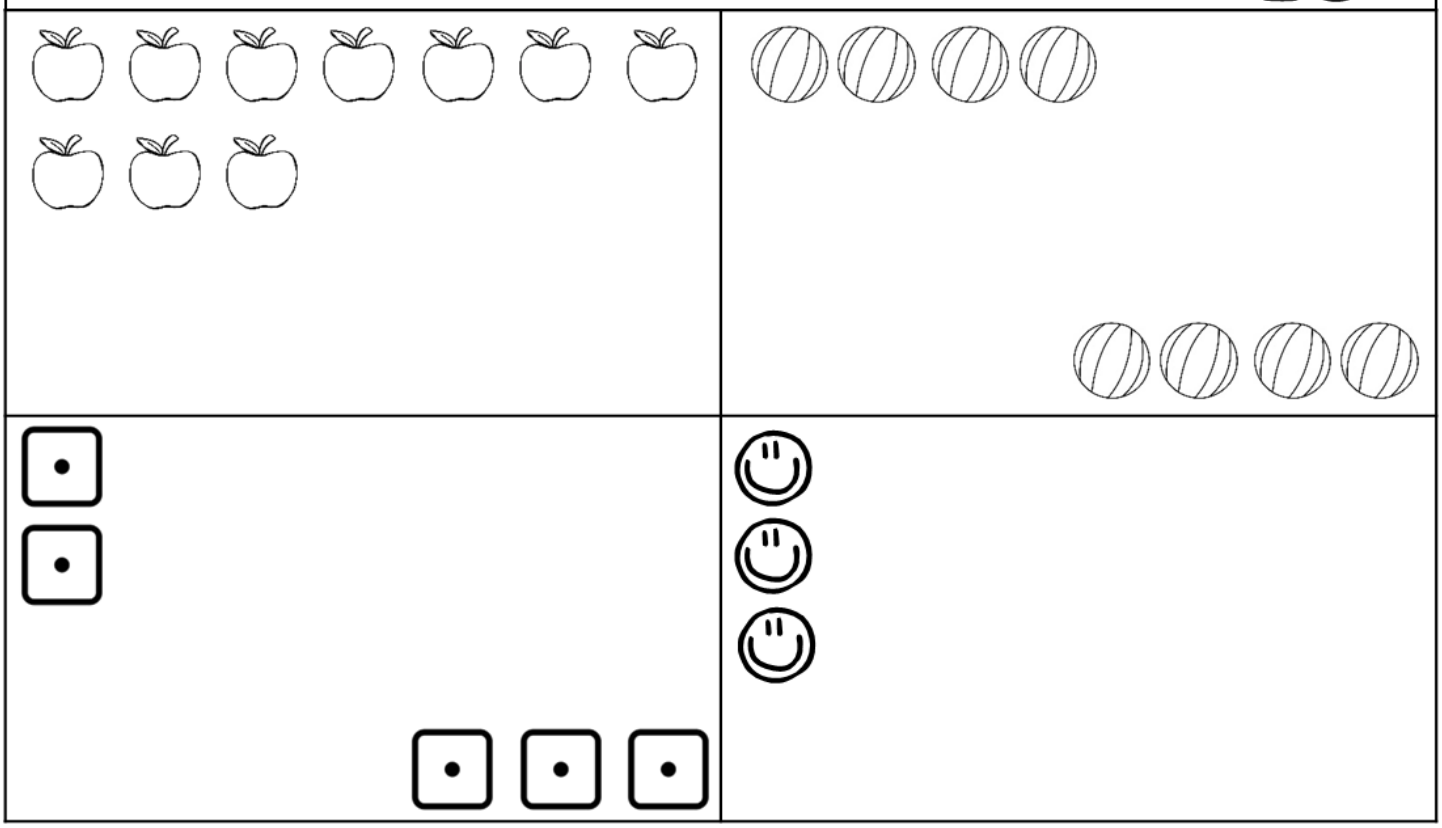

Dibuja lo que falta para tener 15

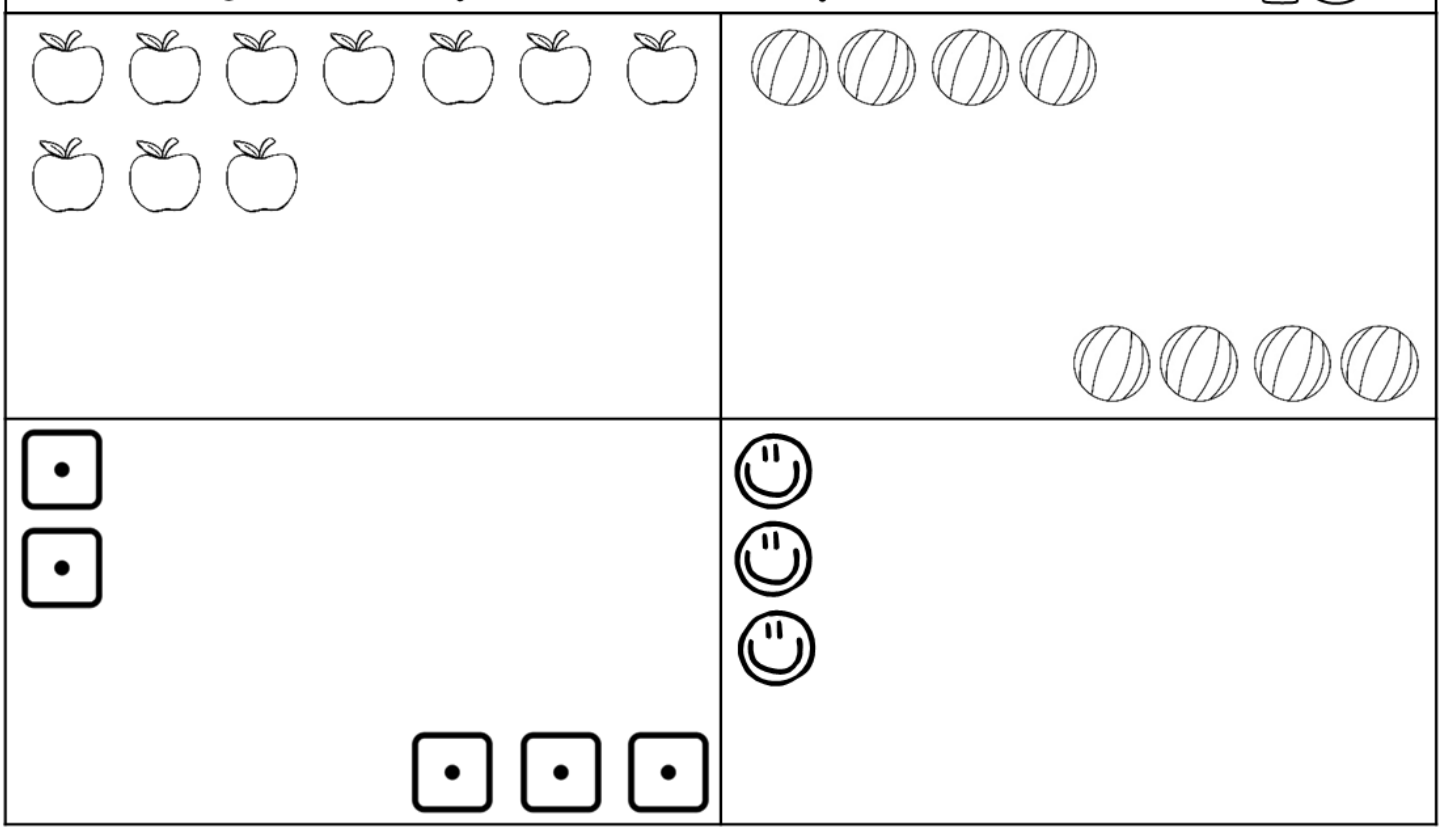

Remarca, cuenta y colorea las cantidades del 11 al 20

11	
12	
13	
14	
15	
16	
17	
18	
19	
20	

Cuenta con la serpiente del 1 al 20. Coloréala y repasa los números.

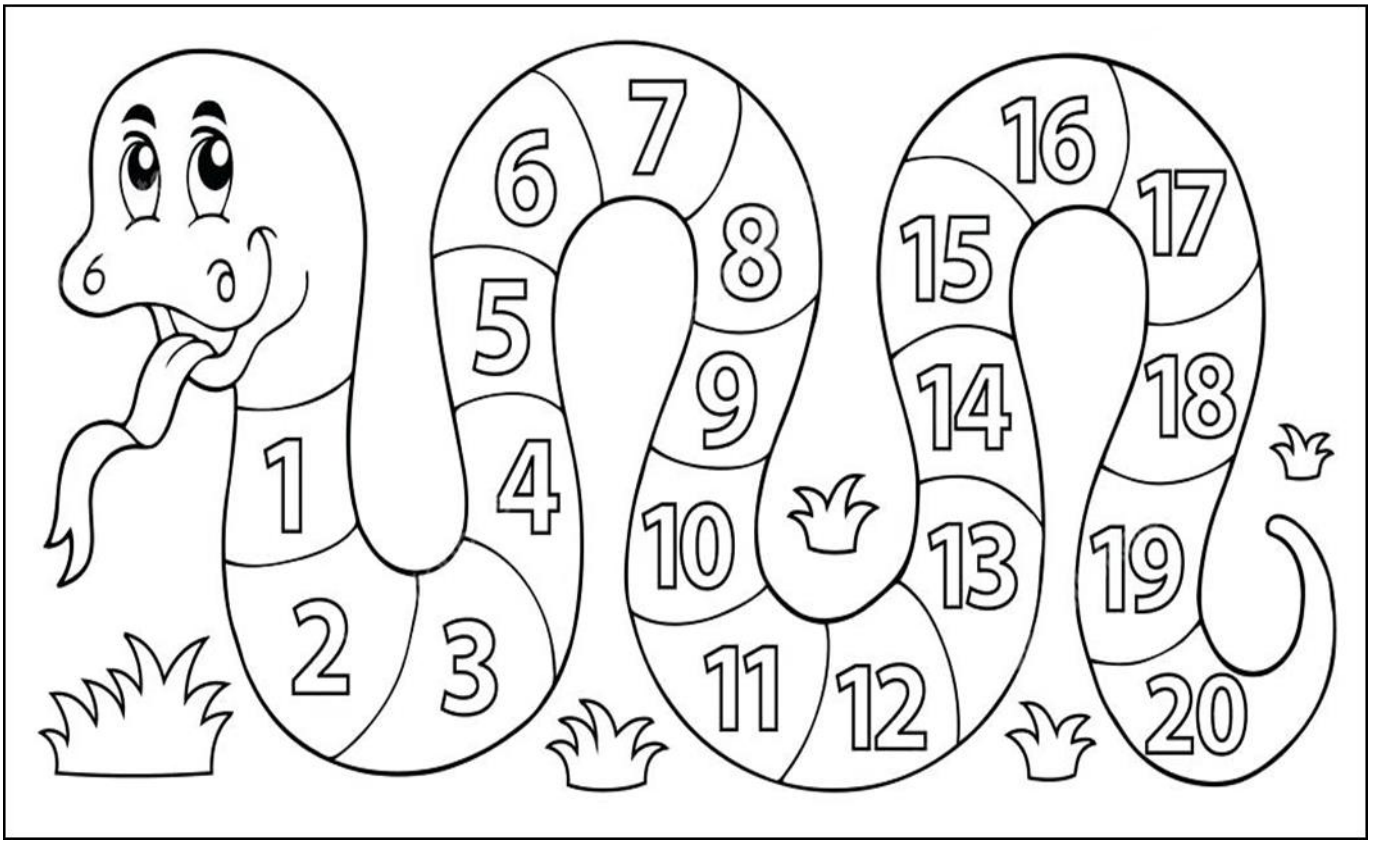

Cuenta con la serpiente del 1 al 20. Coloréala y repasa los números.

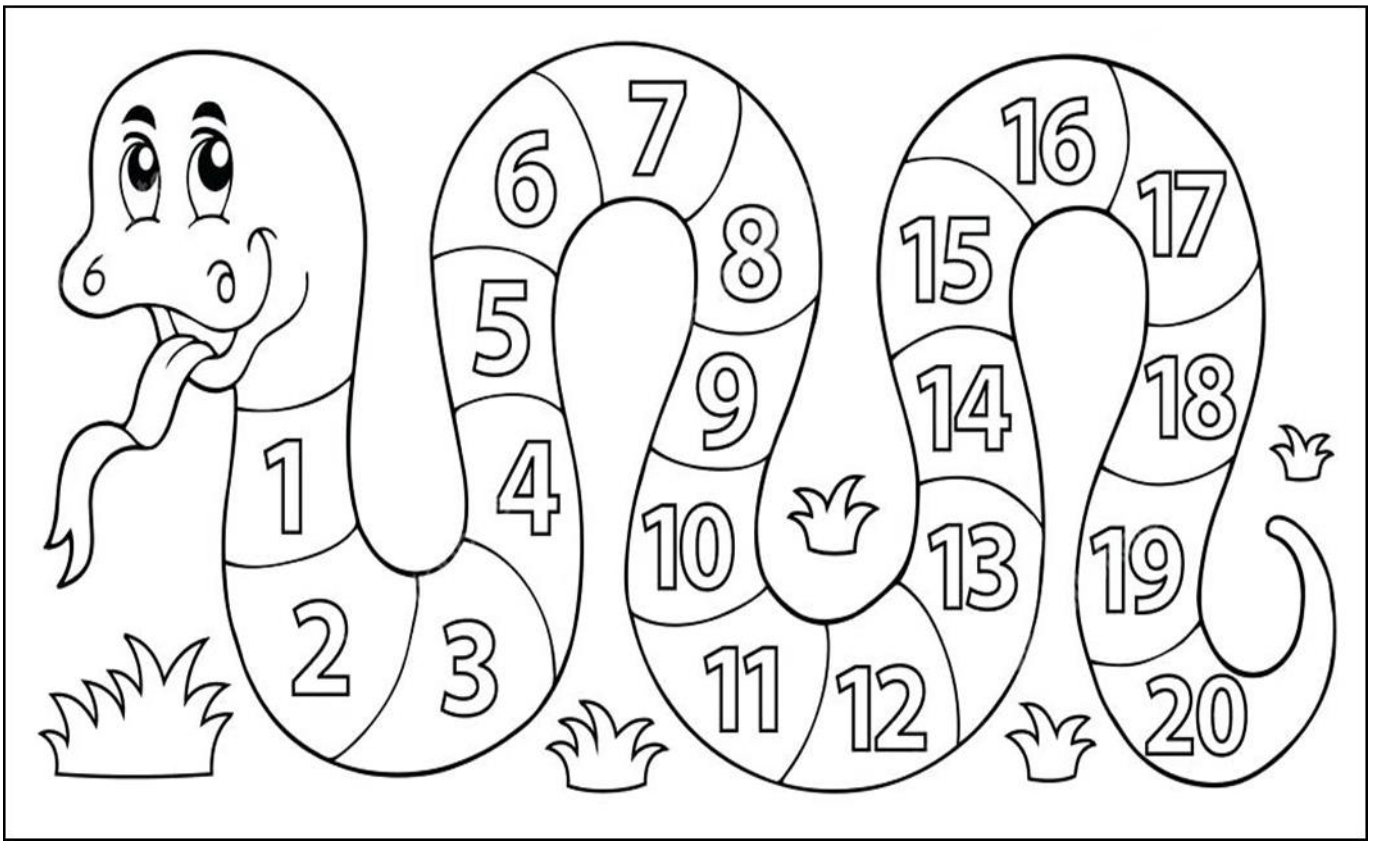

"Carrera hasta 20".

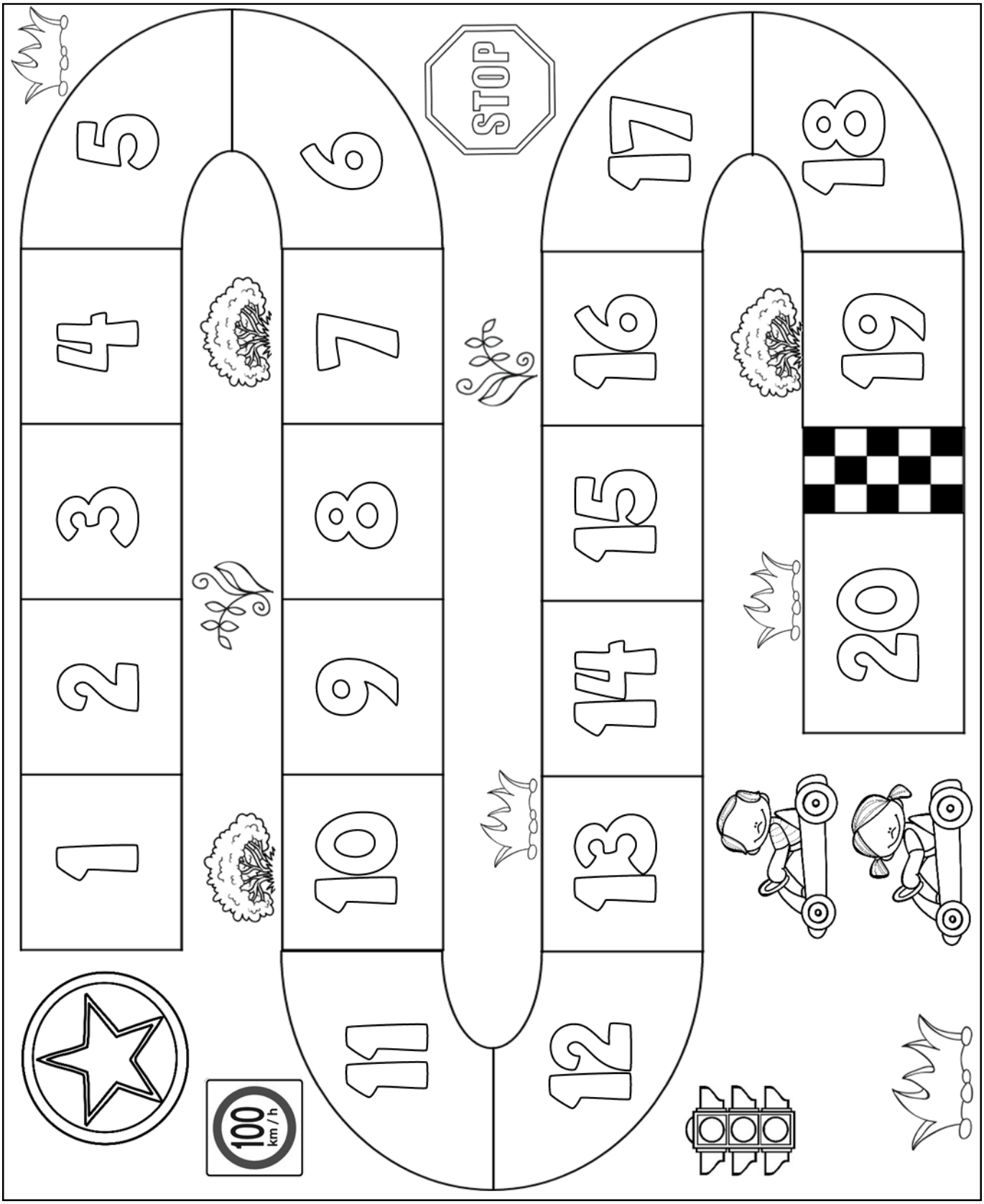

Utiliza el tablero, un dado y una ficha para jugar. Para comenzar ubícate en la estrella.

Variantes del juego:

Jugar con una moneda: lanzarla, si cae sol avanzas 1, si cae águila avanzas 2.

Jugar en reversa comenzando en el 20.

El árbol loco

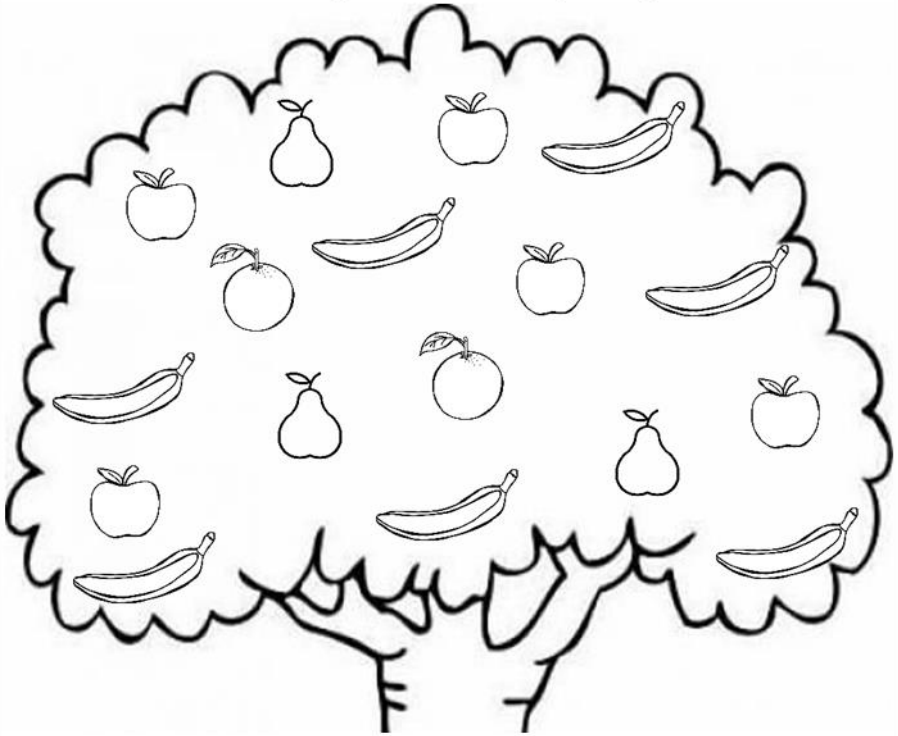

¡A este árbol le crecen diferentes tipos de frutas!
Cuenta cuántas hay de cada una y completa la tabla

Fruta	Marcas	Número

El árbol loco

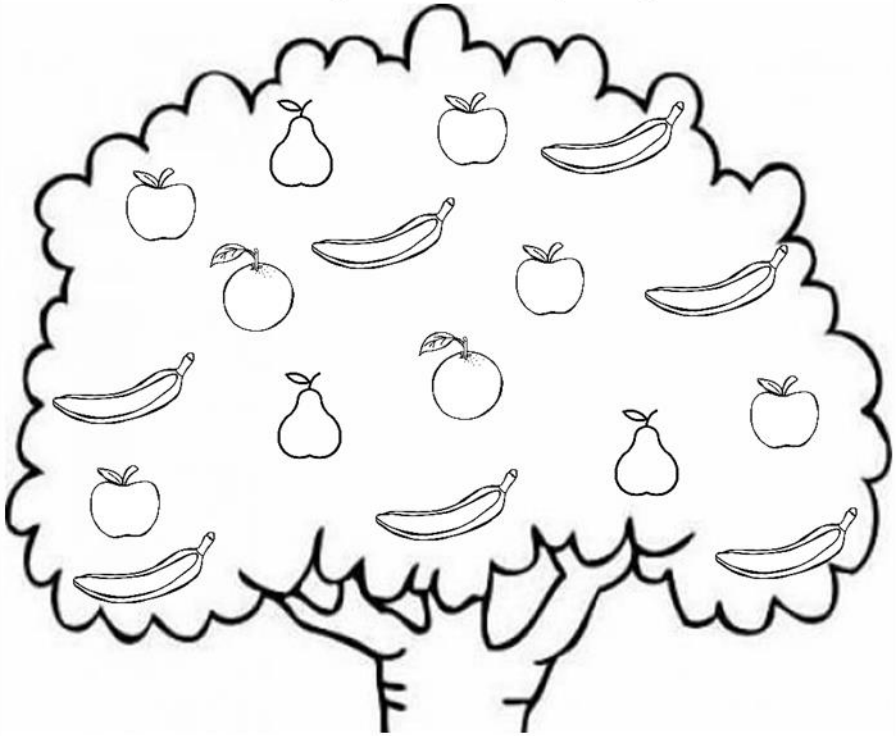

¡A este árbol le crecen diferentes tipos de frutas!
Cuenta cuántas hay de cada una y completa la tabla

Fruta	Marcas	Número

Los animales de la granja

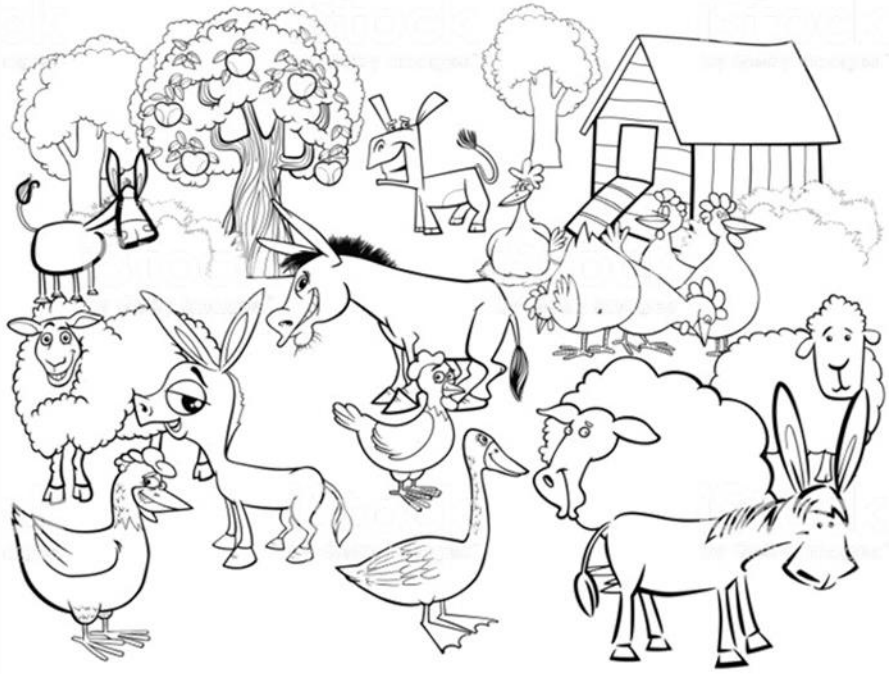

Observa la imagen, cuenta cada tipo de animal y llena la tabla.

Animal	Marcas	Número
Burros	\ \ \ \ \	
Gallinas		
Patos		
Borregos		

Los animales de la granja

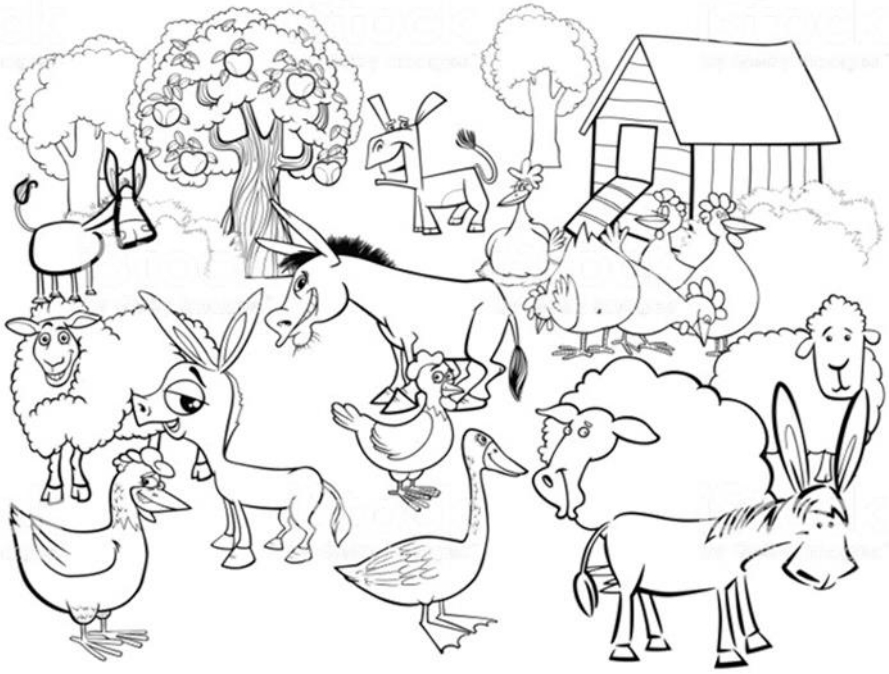

Observa la imagen, cuenta cada tipo de animal y llena la tabla.

Animal	Marcas	Número
Burros	\ \ \ \ \	
Gallinas		
Patos		
Borregos		

¿Cuál animal te gusta más?

Pregunta a 10 personas cuál de los animales de abajo les gusta más, pinta un cuadrito por cada respuesta que te den, al final cuenta cuántos votos tuvo cada animal.

Número total

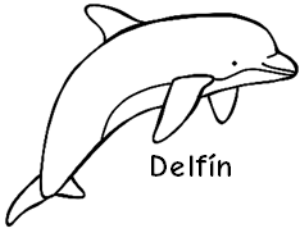

Delfín

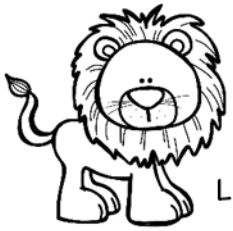

León

Pingüino

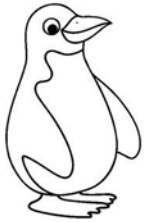

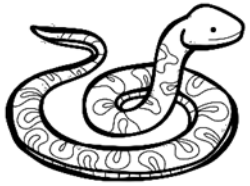

Serpiente

¿Cuál animal te gusta más?

Pregunta a 10 personas cuál de los animales de abajo les gusta más, pinta un cuadrito por cada respuesta que te den, al final cuenta cuántos votos tuvo cada animal.

Número total

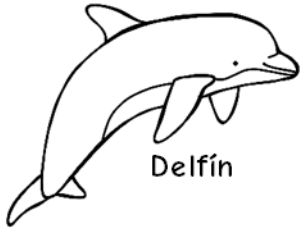

Delfín

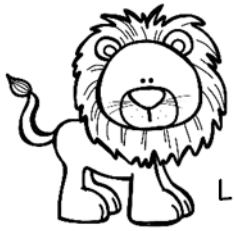

León

Pingüino

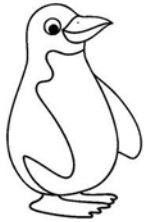

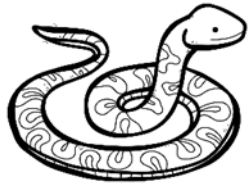

Serpiente

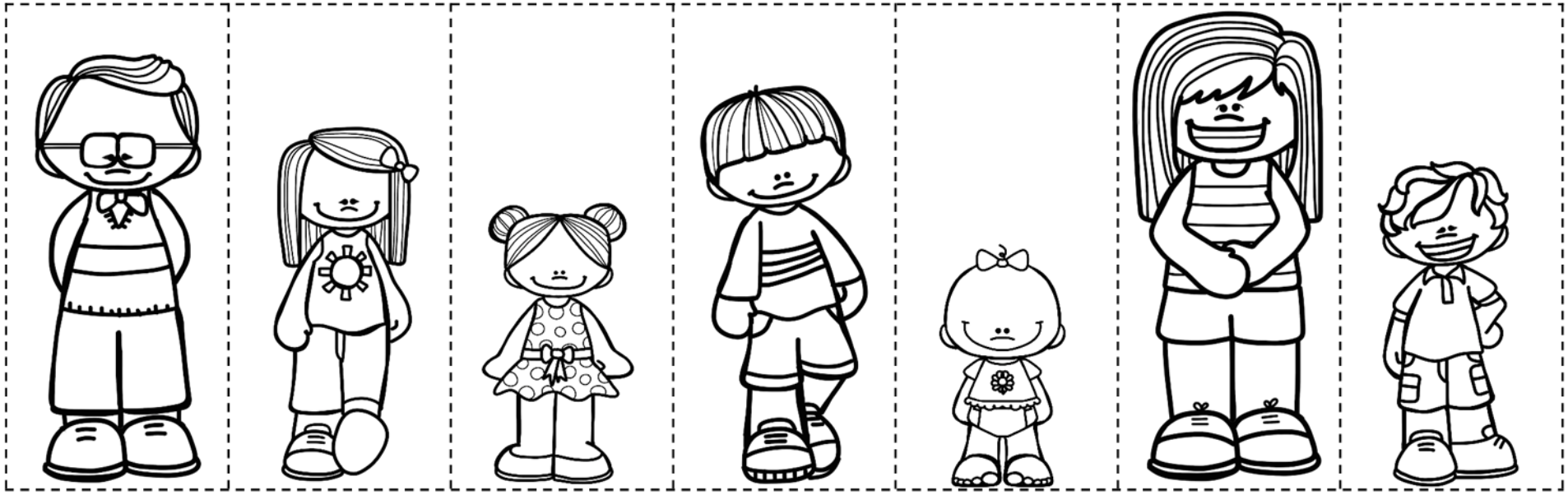

Del más chico al más grande. Recorta y ordena a los niños por estatura del menor al mayor

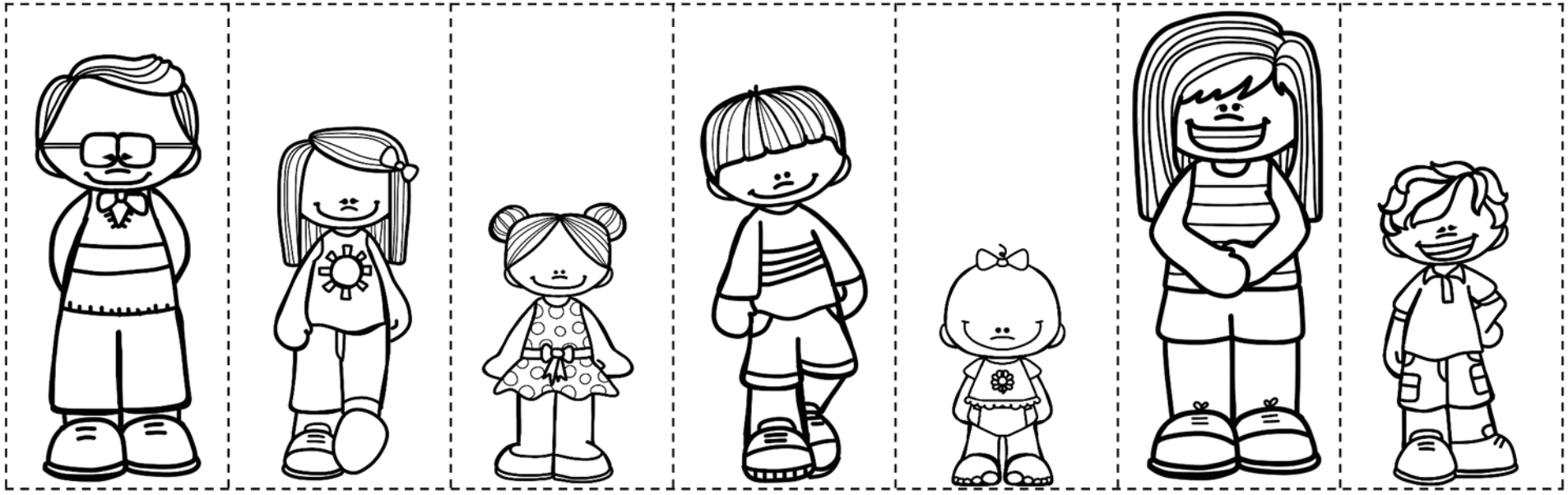

Del más chico al más grande. Recorta y ordena a los niños por estatura del menor al mayor

Ordena los juguetes

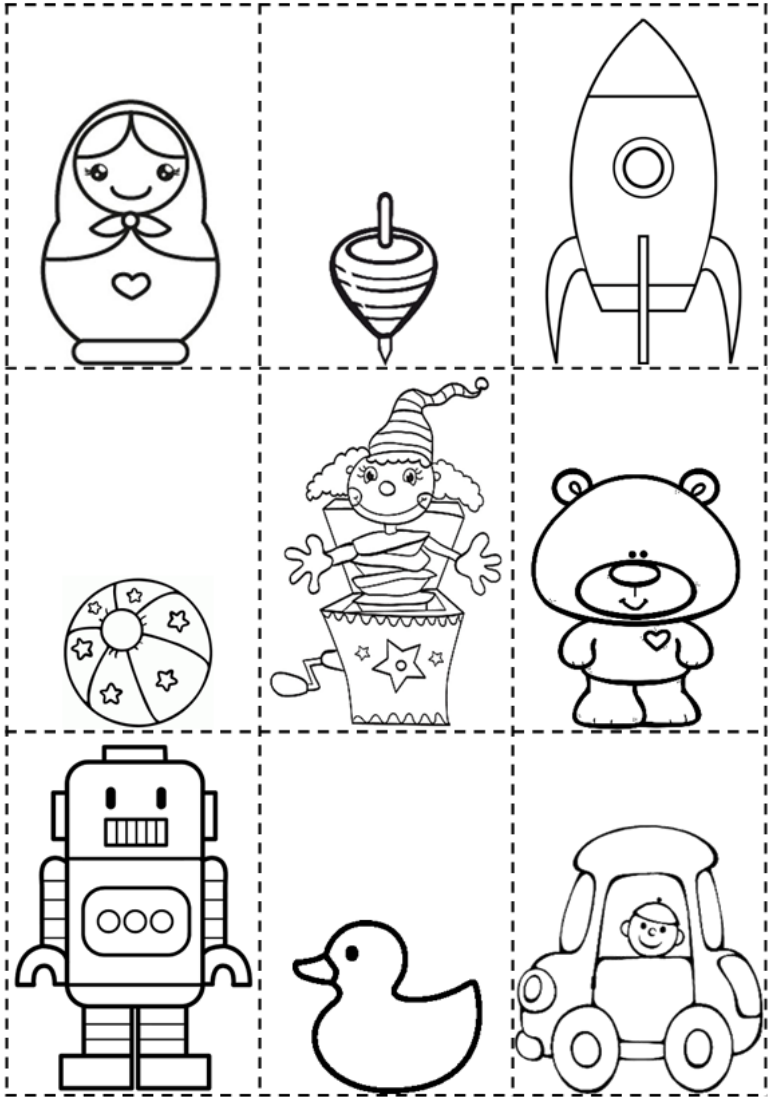

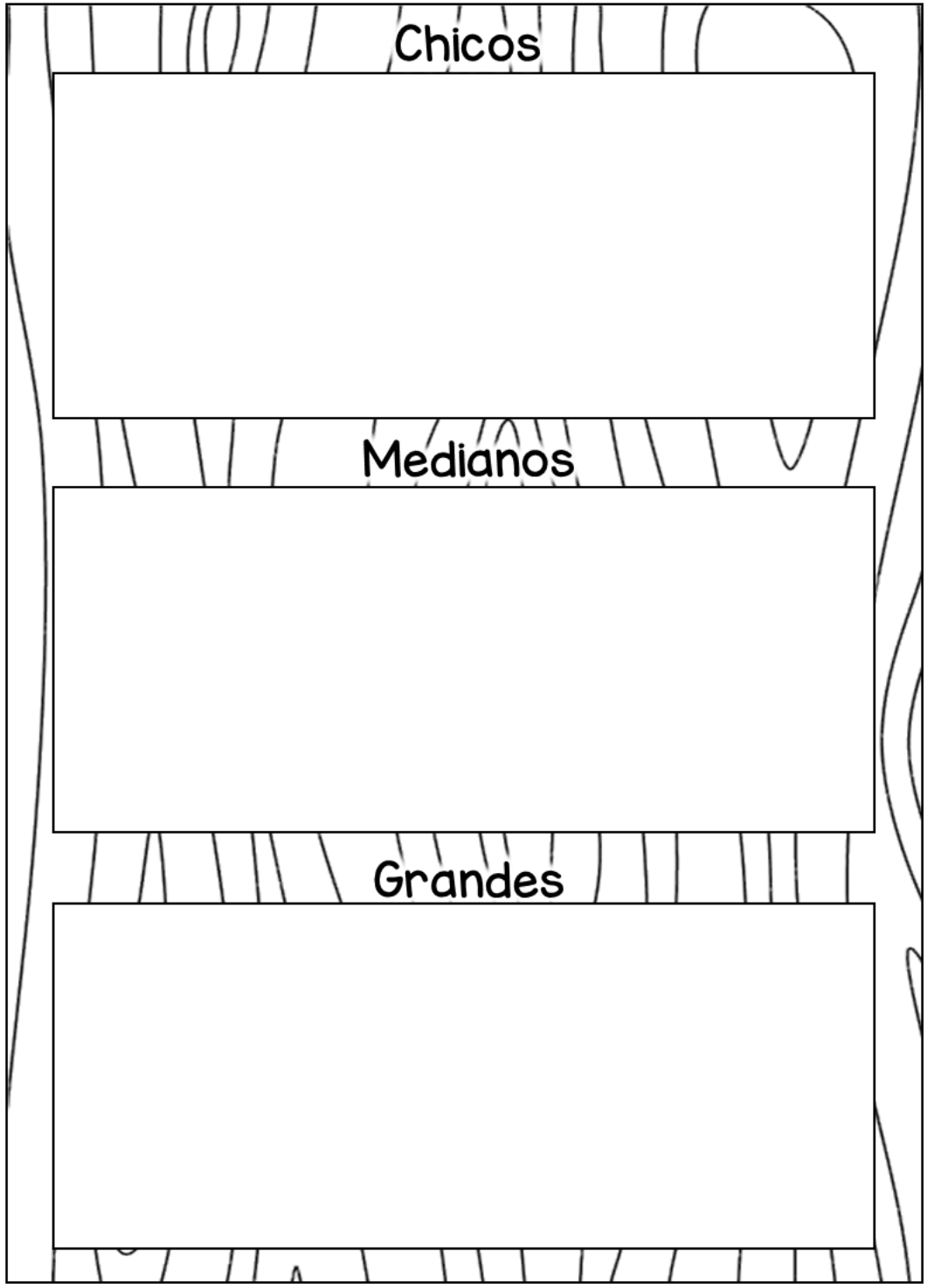

Recorta los juguetes y pégalos dentro del estante, en el lugar que les corresponde según su tamaño.

Vamos a sumar

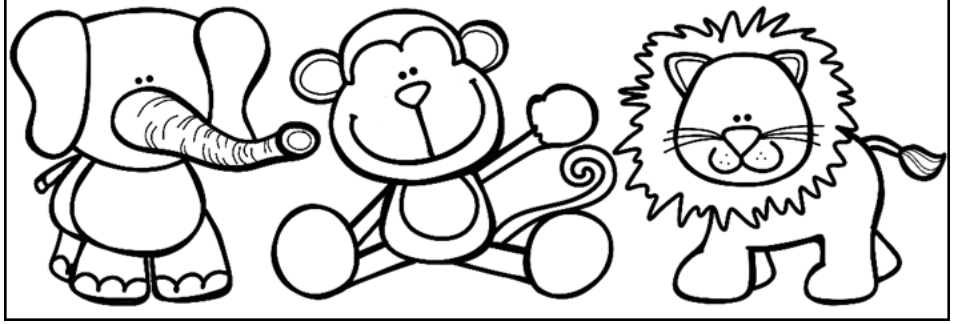

	5	+	4	=	
	6	+	1	=	
	8	+	6	=	
	4	+	7	=	
	8	+	6	=	
	10	+	7	=	
	12	+	0	=	
	9	+	9	=	

Vamos a sumar

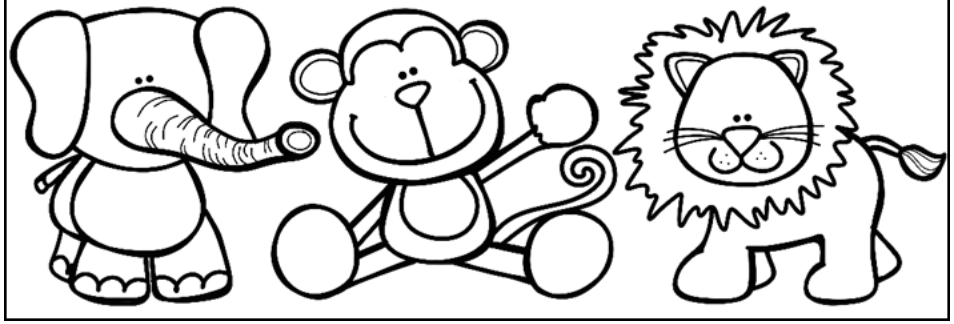

	5	+	4	=	
	6	+	1	=	
	8	+	6	=	
	4	+	7	=	
	8	+	6	=	
	10	+	7	=	
	12	+	0	=	
	9	+	9	=	

Vamos a contar

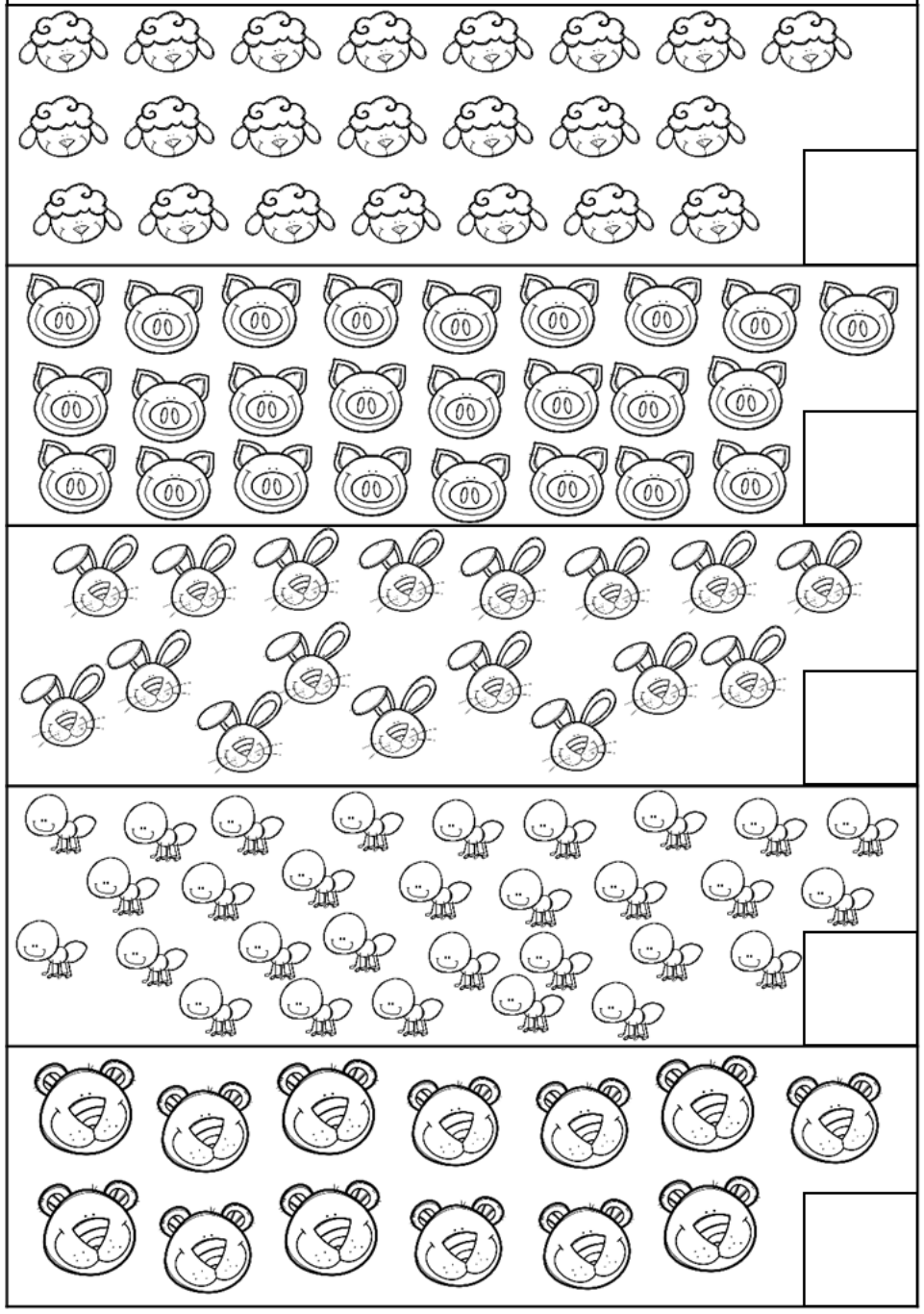

Vamos a contar

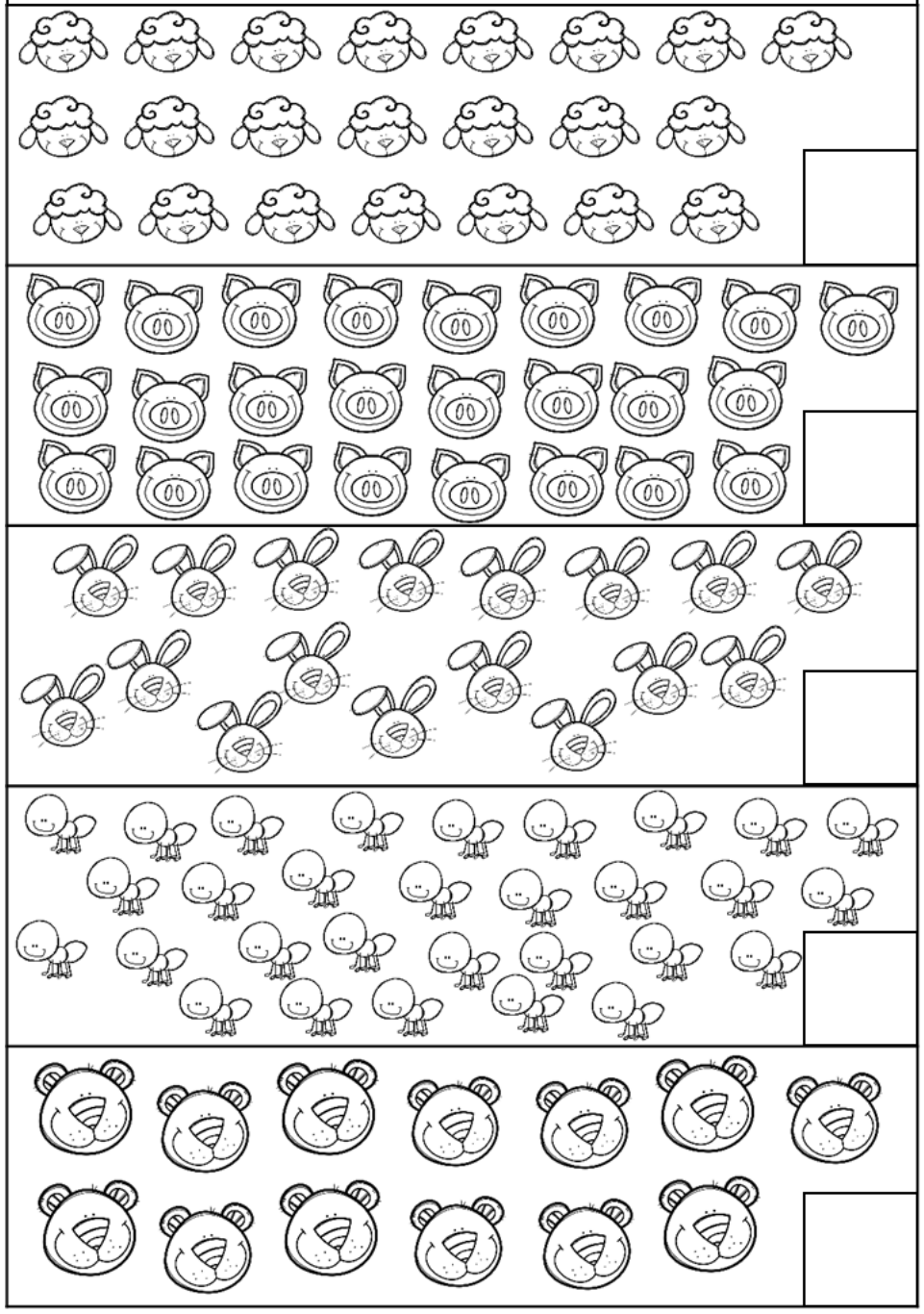

Recorta los peces y pégalos dentro de la pecera en orden, del 1 al 30

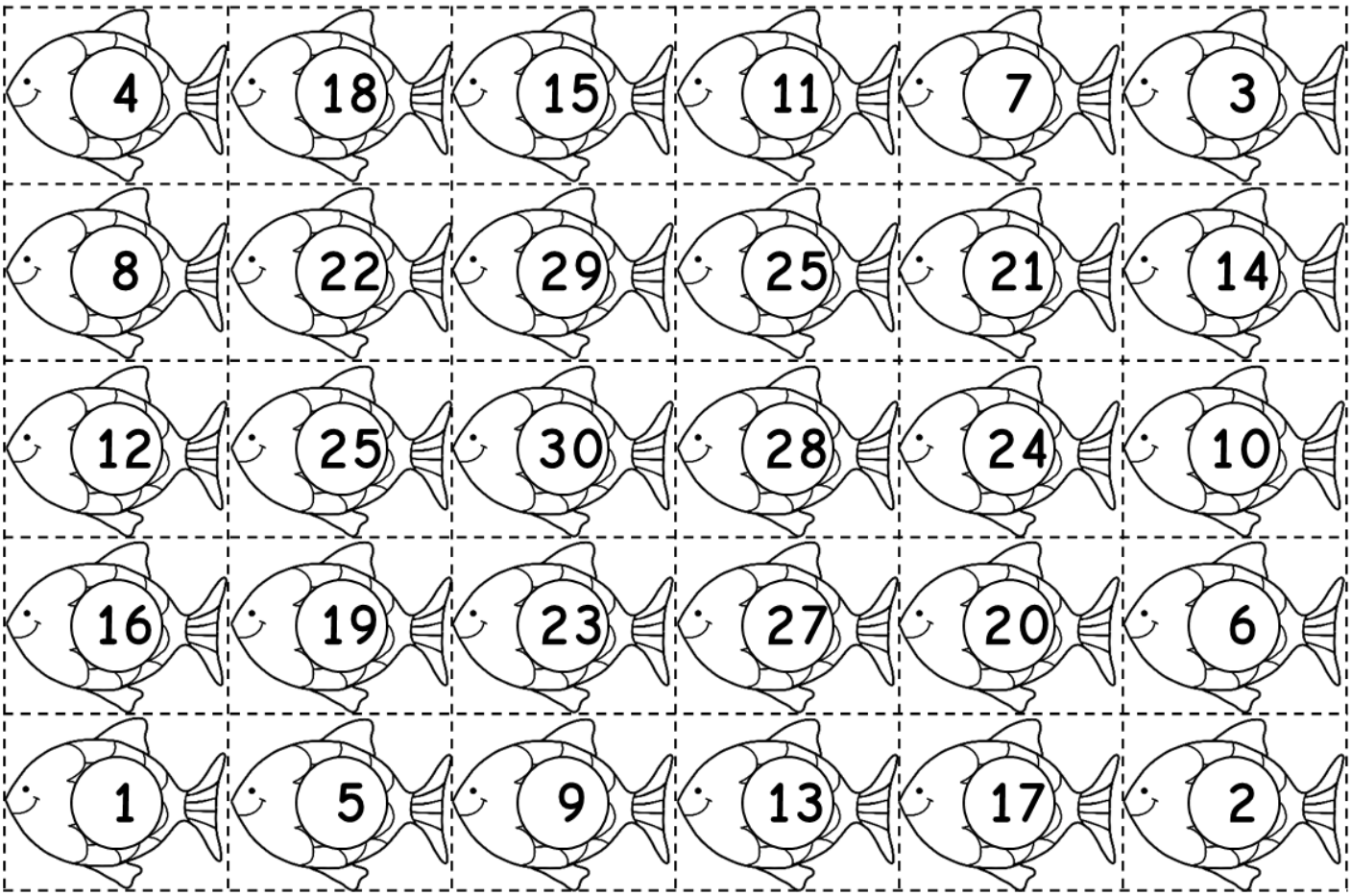

Recorta los peces y pégalos dentro de la pecera en orden, del 1 al 30

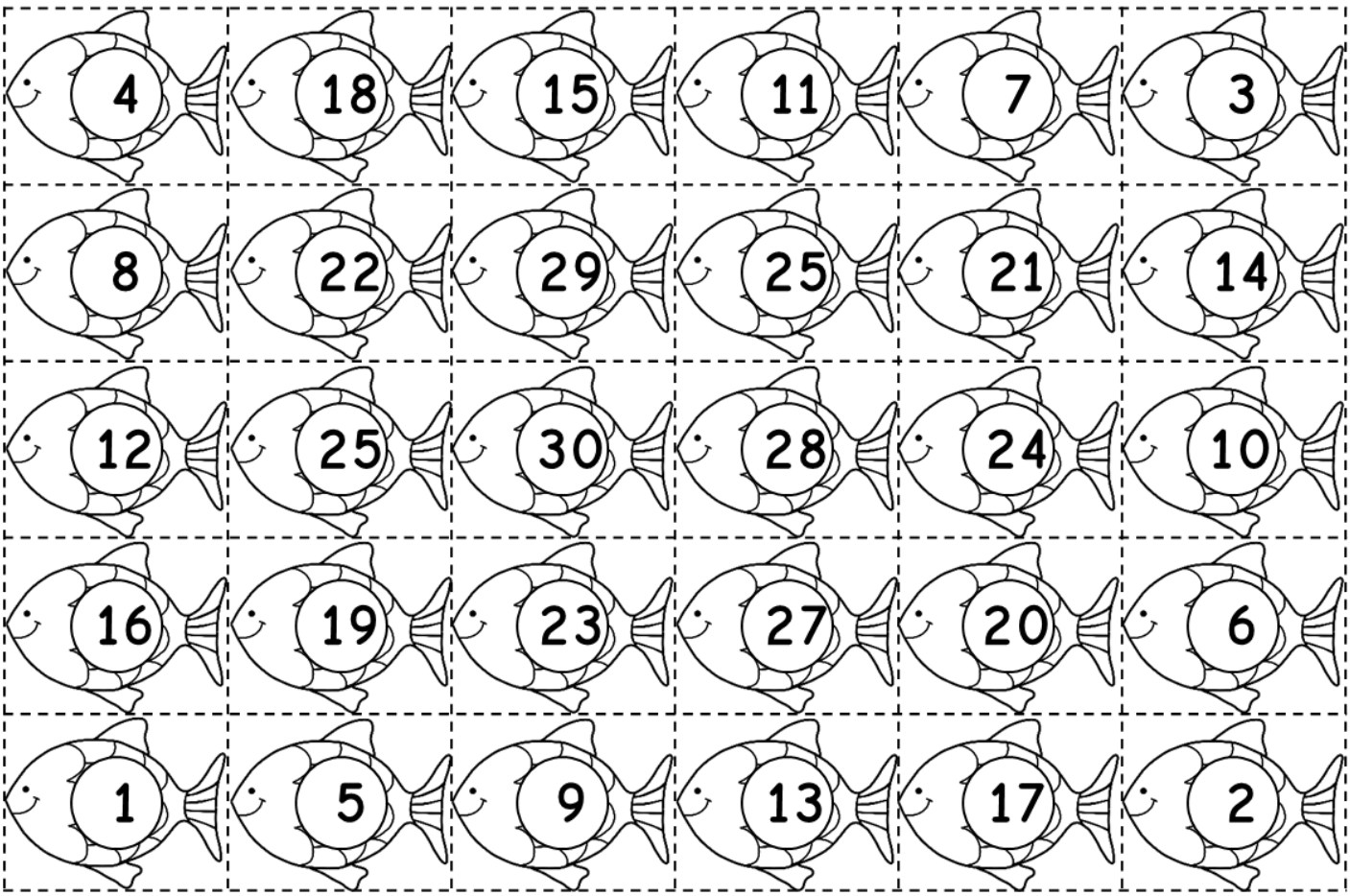